Name: _____ Date: _____

Tens Frame Counting

Instructions: Count the dots in each tens frame and write the correct number on the line.

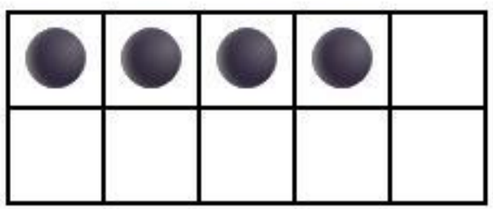

Answer: _____

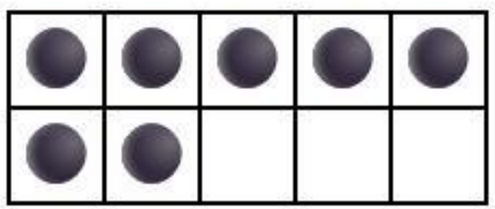

Answer: _____

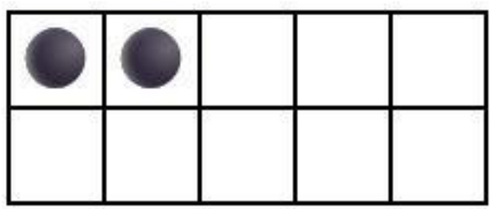

Answer: _____

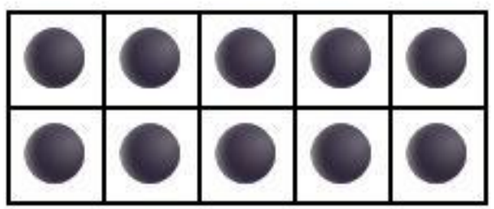

Answer: _____

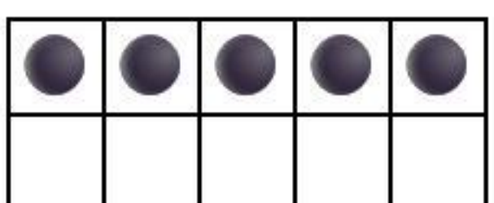

Answer: _____

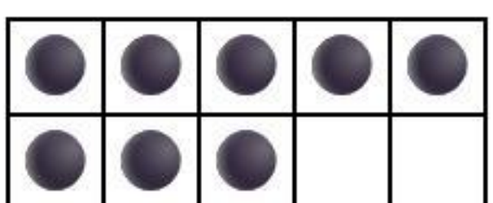

Answer: _____