Name: _____ Date: _____

COUNTING & SEQUENCING

1. Fill in the missing numbers:

1 → 2 → ◯ → 4 → ◯

6 → ◯ → 8 → ◯ → 10

2.

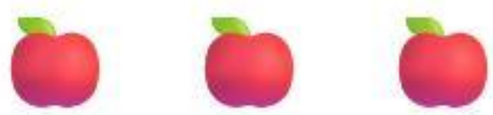

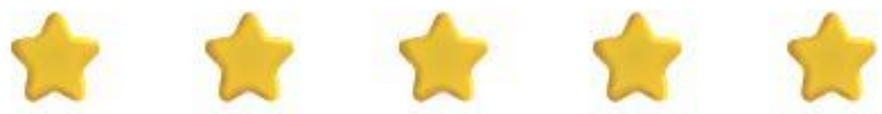

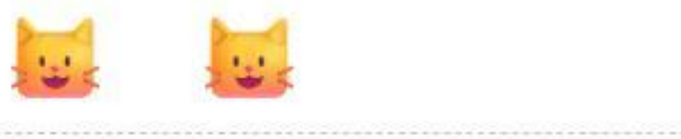

Count the objects and write the number:

3. What comes next?

3	4	5	
7	8		10