Counting with Ten Frames

Name: _____ Date: _____

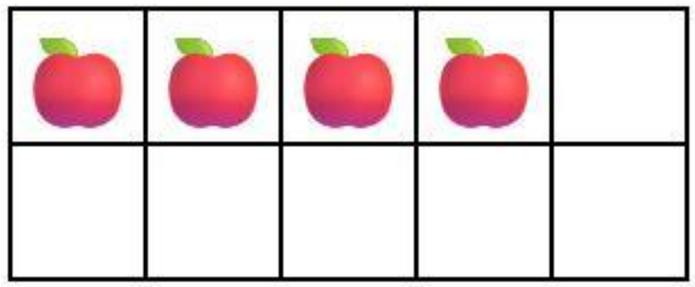

Count the items in the ten frame and write the number in the box.

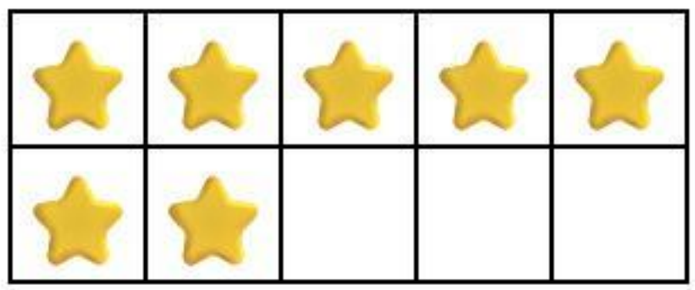

How many?

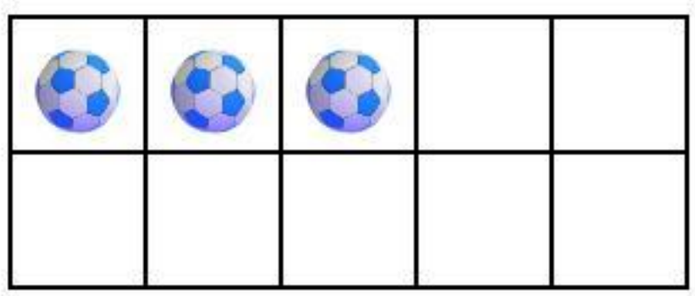

How many?

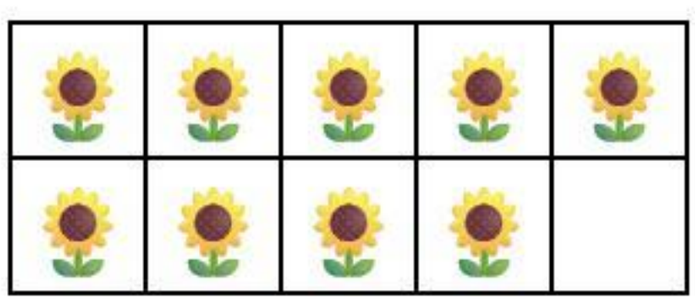

How many?

How many?