Name: _____ Date: _____

MATH TILES: SIMPLE ADDITION

🍎🍎 + 🍎

2 + 1 = ☐

⭐ + ⭐⭐

1 + 2 = ☐

🍪🍪 + 🍪🍪

2 + 2 = ☐

🎈🎈🎈 + 🎈

3 + 1 = ☐

🐱 + 🐱🐱🐱🐱

1 + 4 = ☐

🐟🐟 + 🐟🐟🐟

2 + 3 = ☐

Count the shapes, add the numbers, and write the correct answer in the box.