Name: Date:

DOMINO ADDITION

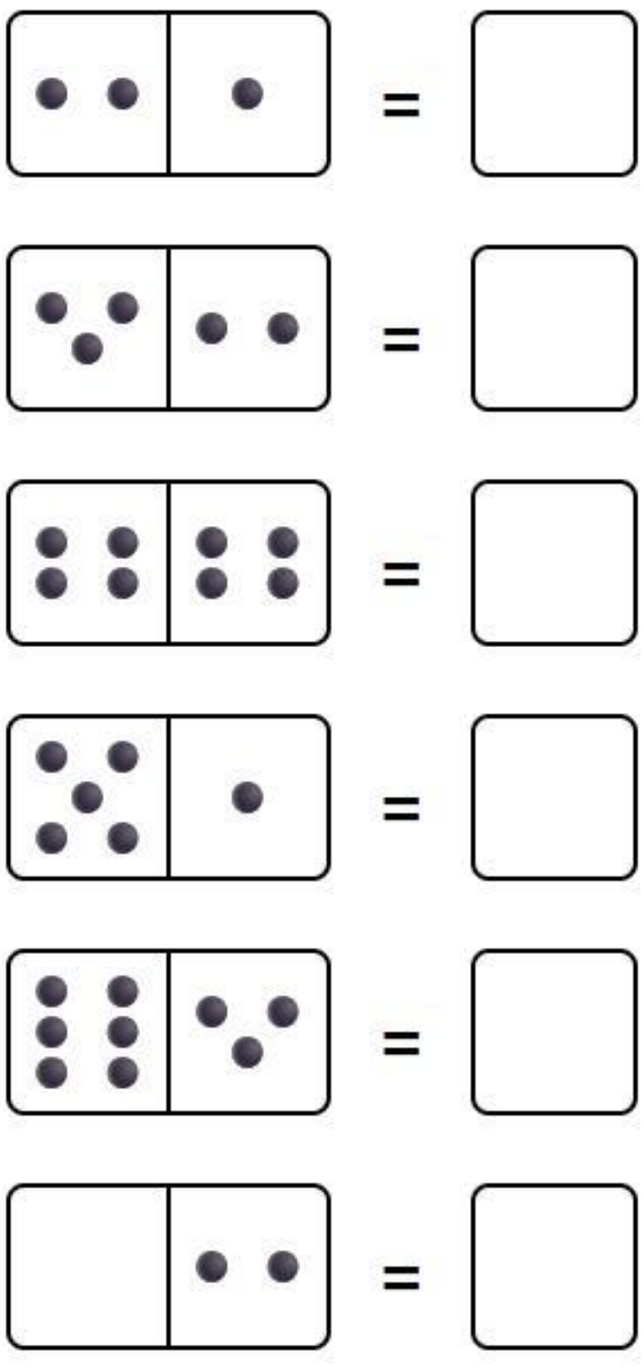

Count the dots on each side of the domino. Write the sum in the box.