Name: _____ Date: _____

CVC SUBTRACTION MATCH

Solve the subtraction problems, then draw a line to connect to the correct answer.

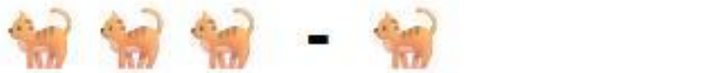

•

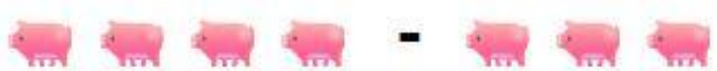

•

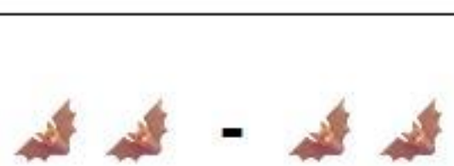

•

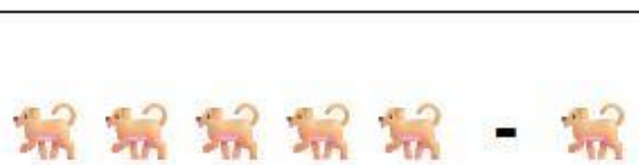

•

• 0

• 3

• 2

• 4

• 1