Name: _____ Date: _____

MISSING NUMBERS: SUBTRACTION

FIND THE MISSING NUMBER TO MAKE THE EQUATION TRUE.

🍎 🍎 🍎 🍎 🍎

5 − ☐ = 2

🐱 🐱 🐱

☐ − 1 = 3

⭐ ⭐ ⭐ ⭐ ⭐ ⭐ ⭐

7 − ☐ = 4

🎈 🎈 🎈 🎈 🎈

☐ − 2 = 5

🍪 🍪 🍪 🍪 🍪 🍪

6 − ☐ = 3

🐶 🐶

☐ − 4 = 2

🍄 🍄 🍄 🍄 🍄 🍄 🍄 🍄

8 − ☐ = 1

🐸 🐸 🐸 🐸

☐ − 0 = 4

Score: _____ / 8