Ten Frame Subtraction

Name: _____ Date: _____

Cross out the circles ✕ to subtract. Write the answer in the box.

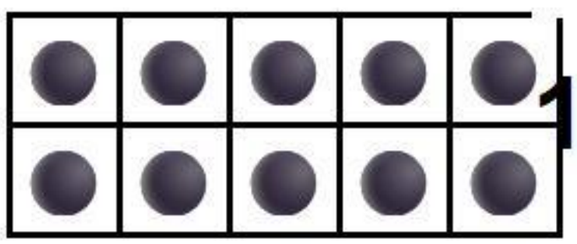

10 − 4 = ☐

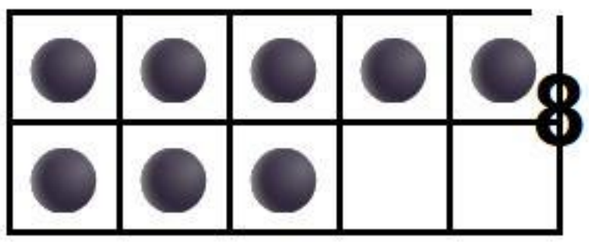

8 − 3 = ☐

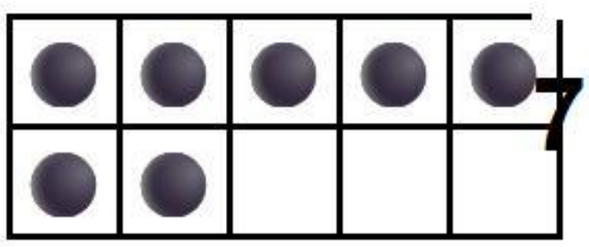

7 − 5 = ☐

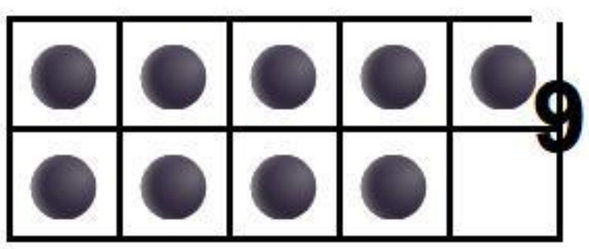

9 − 2 = ☐

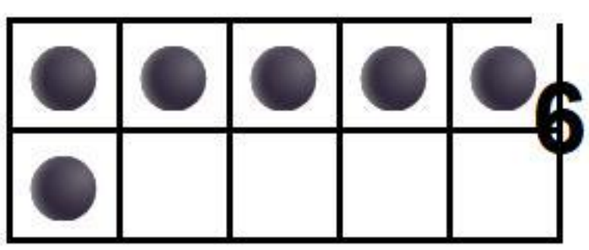

6 − 3 = ☐