Subtraction Practice

Name: _____ Date: _____

Directions: Cross out the pictures to solve the subtraction problem. Write the answer in the box.

5 - 2

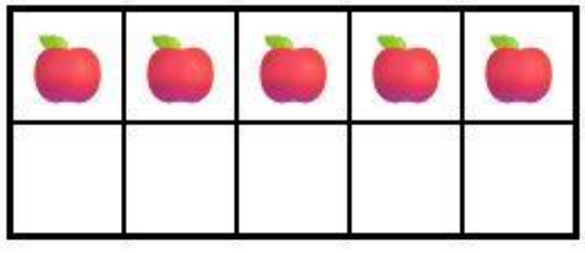

= ☐

7 - 3

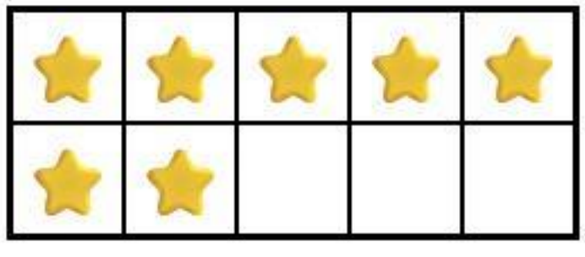

= ☐

10 - 6

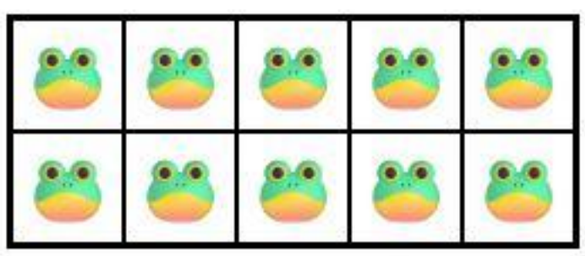

= ☐

8 - 4

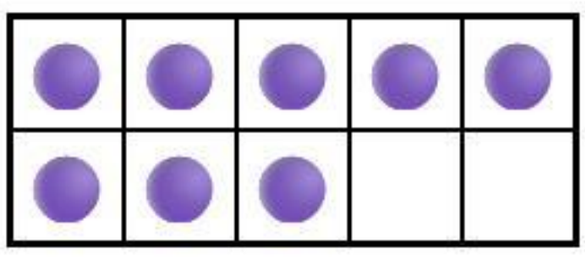

= ☐

6 - 1

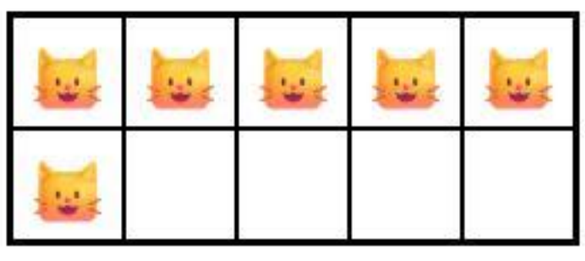

= ☐