Name: _____ Date: _____

TEN FRAME SUBTRACTION

How many dots must be taken away to get the answer? Fill in the box.

10 − ☐ = 6

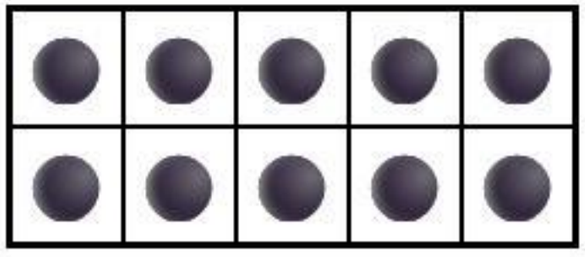

10 − ☐ = 8

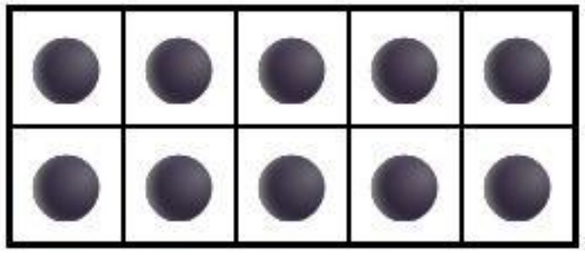

10 − ☐ = 5

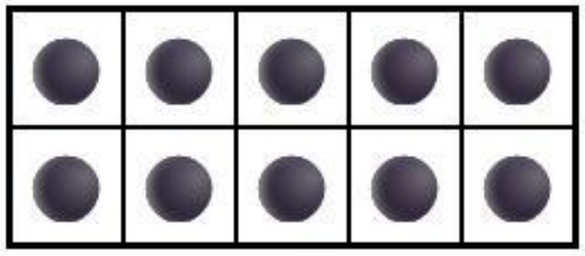

10 − ☐ = 3

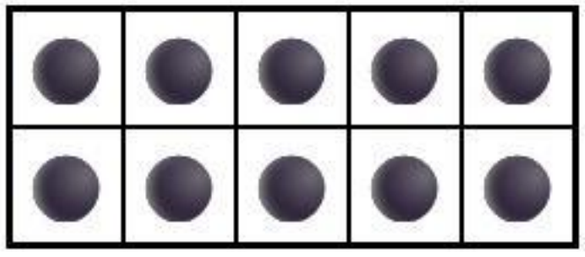

10 − ☐ = 9

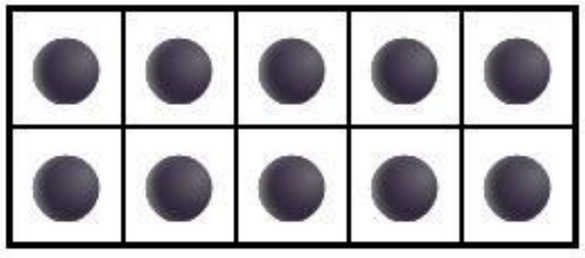