Name: _____ Date: _____

SUBTRACTING WITH TEN FRAMES

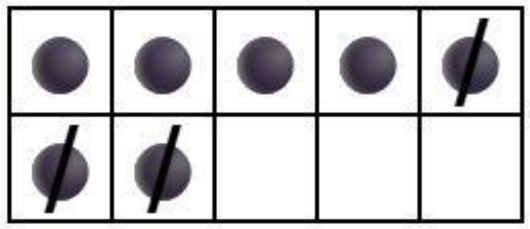

7 – 3 = ☐

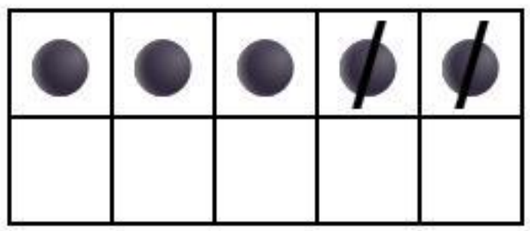

5 – 2 = ☐

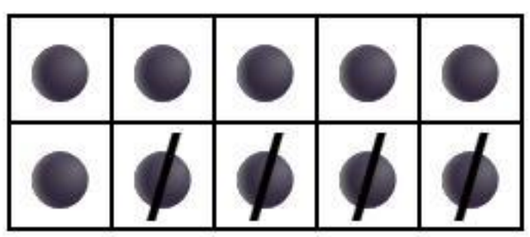

10 – 4 = ☐

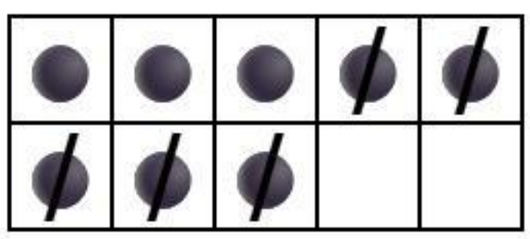

8 – 5 = ☐

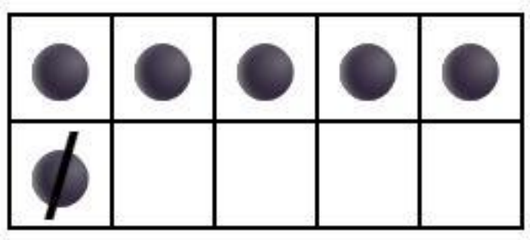

6 – 1 = ☐