Name: _____ Date: _____

Shape Tally Activity

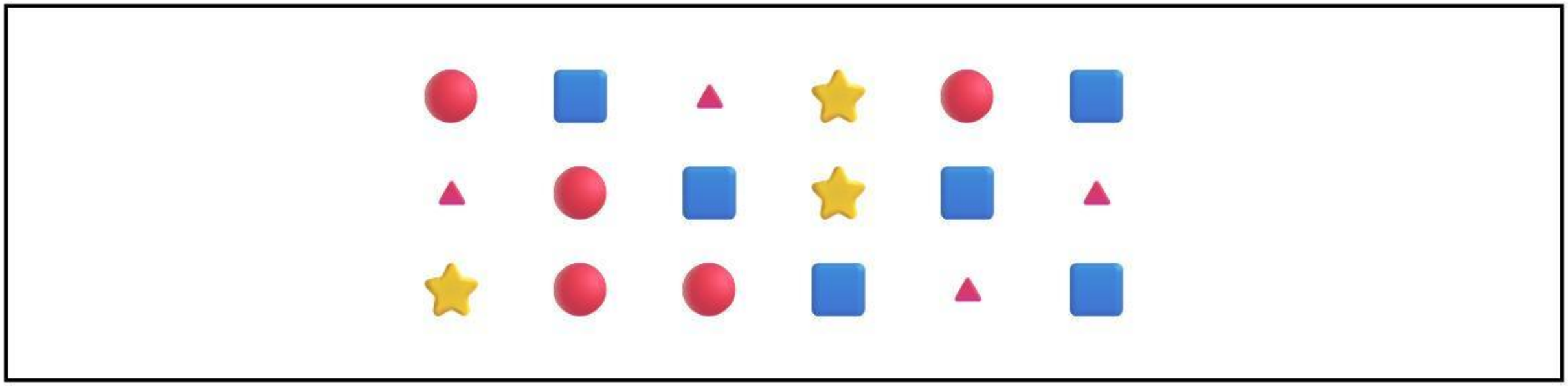

Instructions: Look at the shapes in the box. Count each shape and draw tally marks in the chart.

SHAPE	TALLY MARKS	TOTAL NUMBER
Circle		
Square		
Triangle		
Star		

Data Analysis

1. Which shape do you see the most? _____

2. Which shape do you see the least? _____

3. How many squares and stars are there together? _____