Name: _____ Date: _____

MATHEMATICS: CLASSIFYING & COUNTING

1.

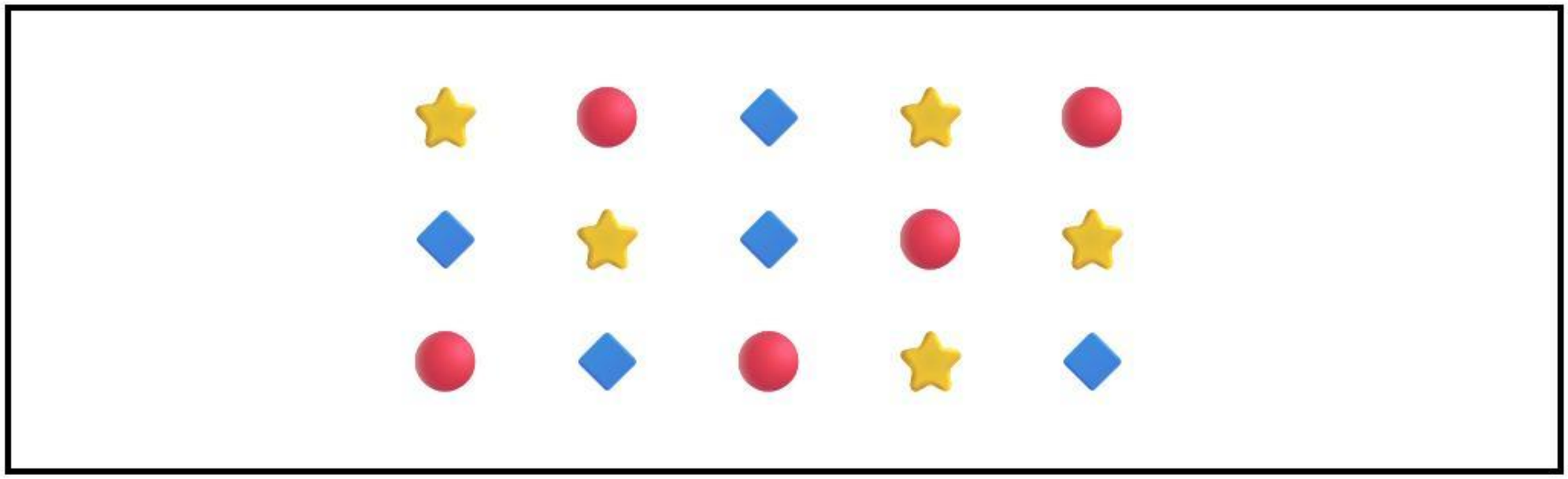

Count and Classify: Look at the items in the big box. Count how many of each shape there are. Write the number in the small box.

STARS	CIRCLES	DIAMONDS

2.

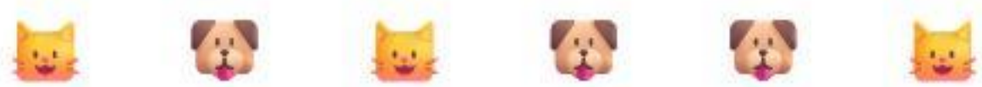

Sorting Data: Sort the animals below into the correct column by drawing them or using tally marks.

Cats	Dogs