Weight & Measurement Activity

Name: _____ Date: _____

PART 1: WHICH IS HEAVIER?

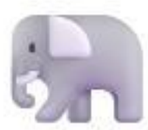

Look at the objects. Circle the object that is **heavier**.

Elephant

VS

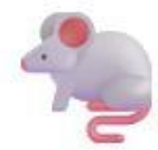

Mouse

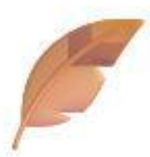

Feather

VS

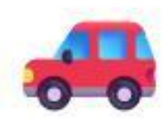

Car

PART 2: WEIGHING WITH BLOCKS

Count the cubes ( ) on the scale to find the weight of the object. Write the number in the box.

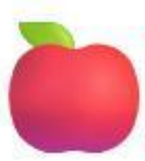

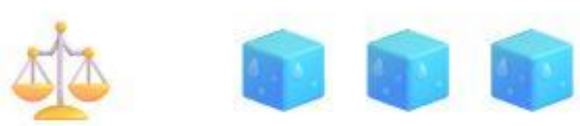

Weight: ☐

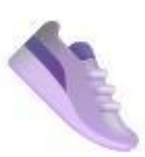

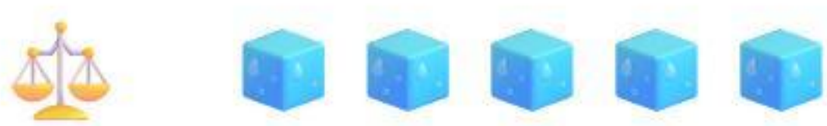

Weight: ☐

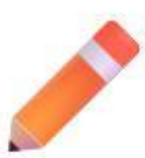

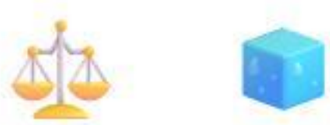

Weight: ☐

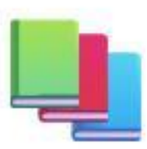

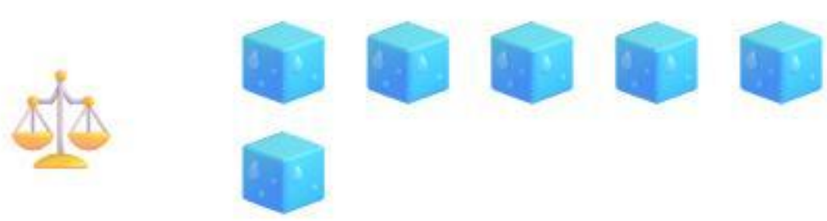

Weight: ☐

🌟 Good Job! 🌟