NAME: _____ DATE: _____

ESTIMATING LENGTH

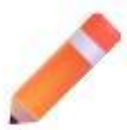

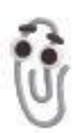

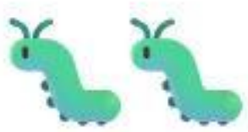

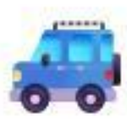

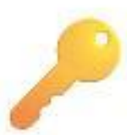

Directions: Look at the object. Count the blocks to measure its length. Write the number in the box.