Name: _____ Date: _____

COUNTING: MORE OR LESS

1.

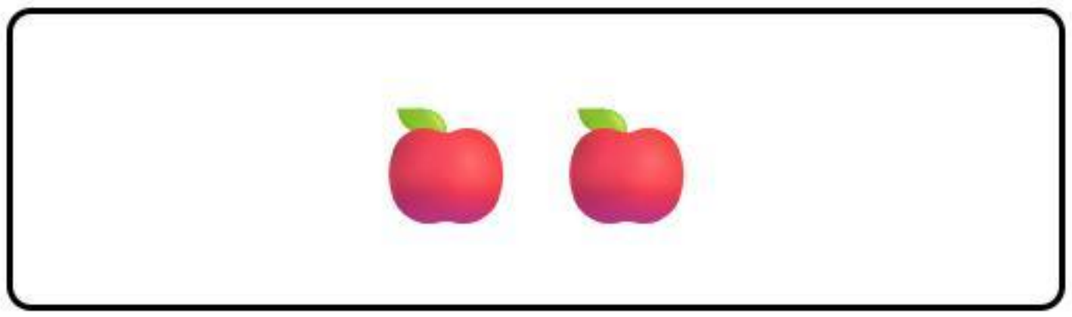

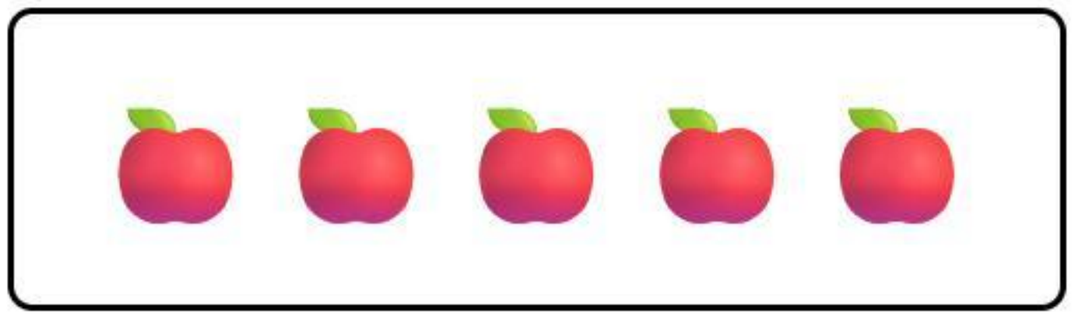

Circle the box that has <u>MORE</u> apples.

2.

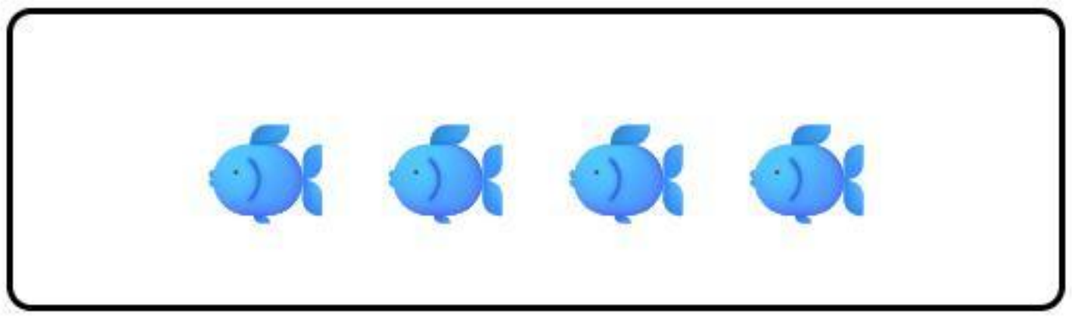

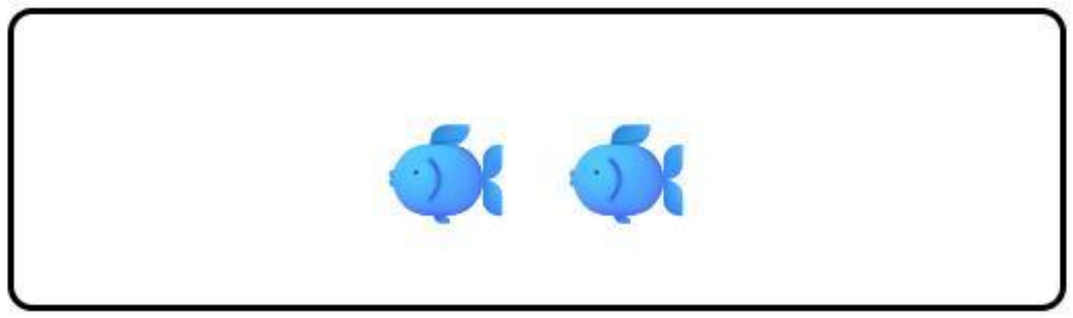

Circle the box that has <u>LESS</u> fish.

3.

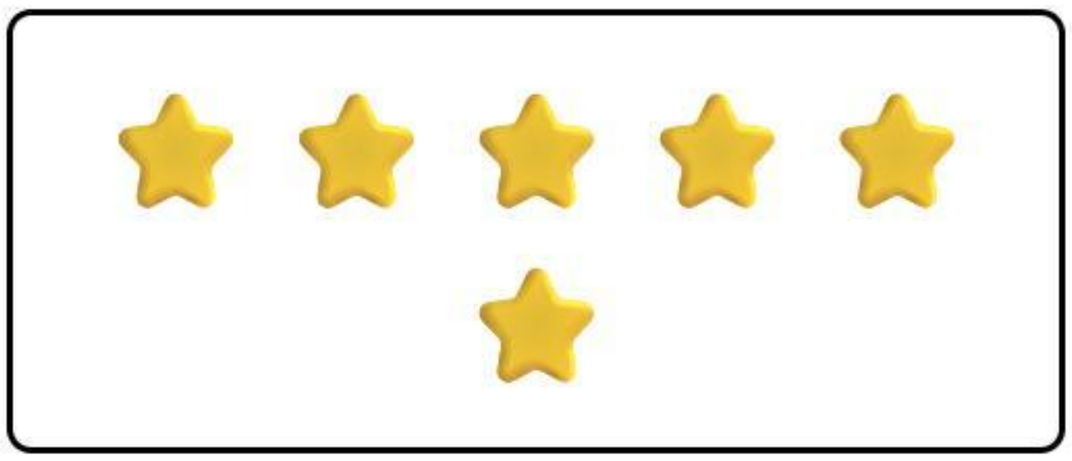

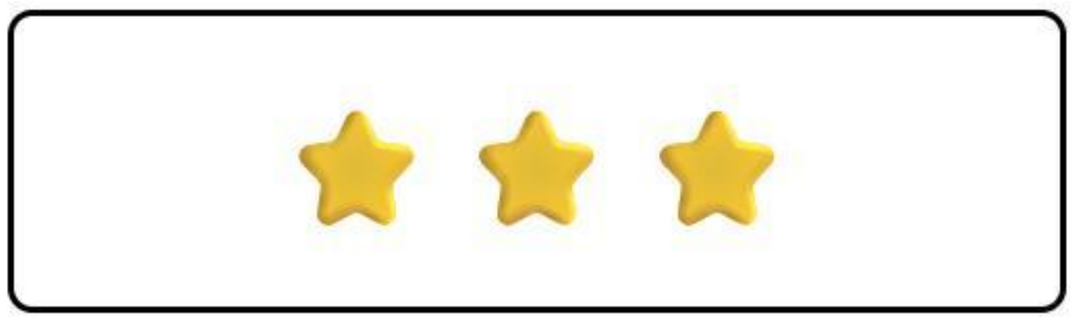

Circle the box that has <u>MORE</u> stars.

4.

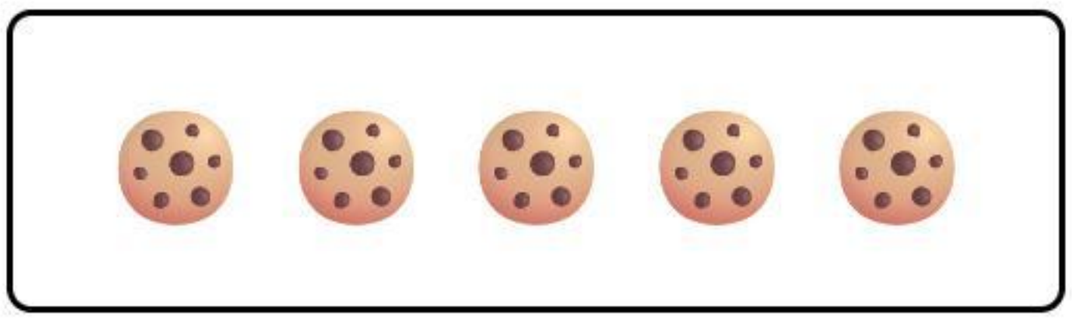

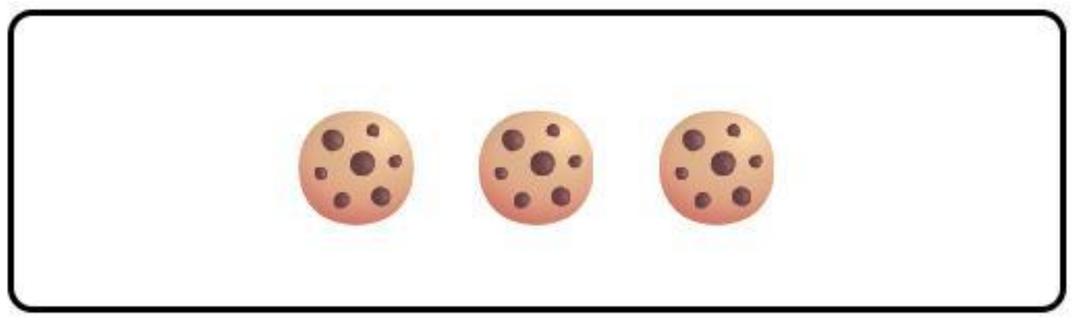

Circle the box that has <u>LESS</u> cookies.