Name: _____ Date: _____

MEASUREMENT & SIZE WORKSHEET

1.

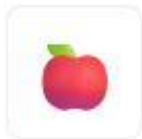

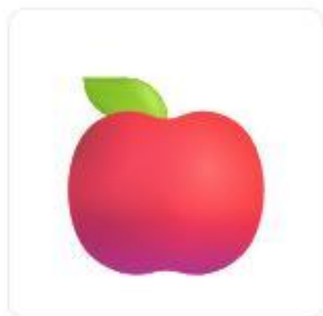

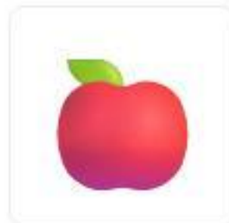

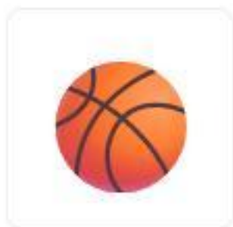

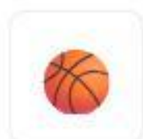

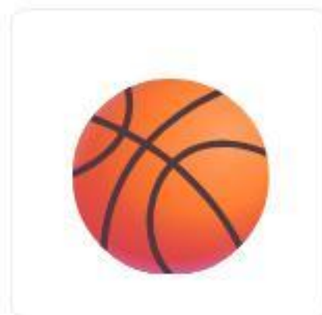

Circle the BIGGEST object in each row.

2.

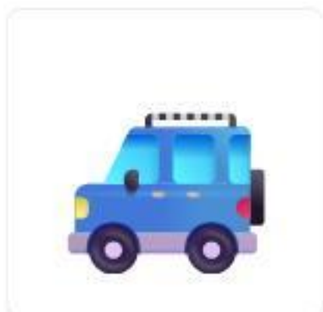

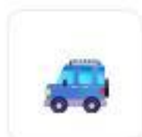

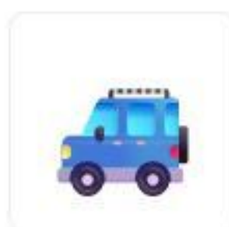

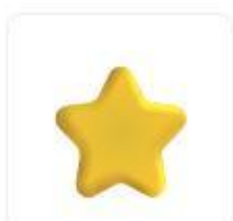

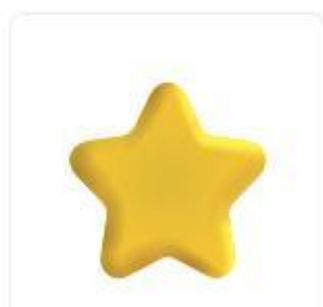

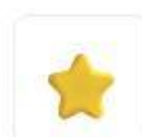

Circle the SMALLEST object in each row.

3.

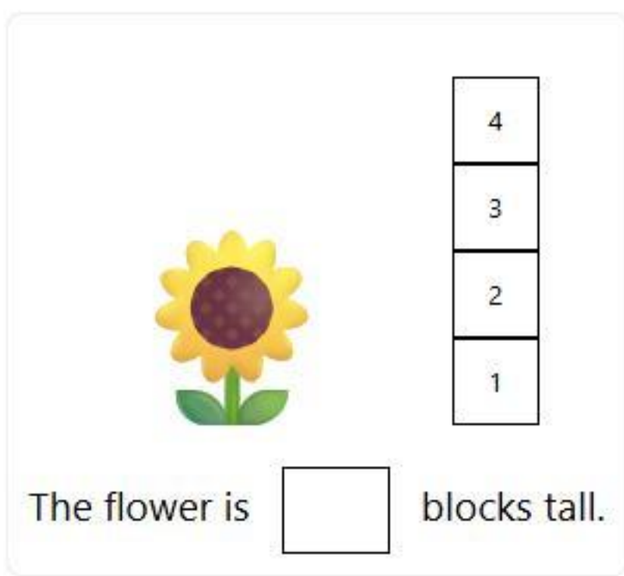

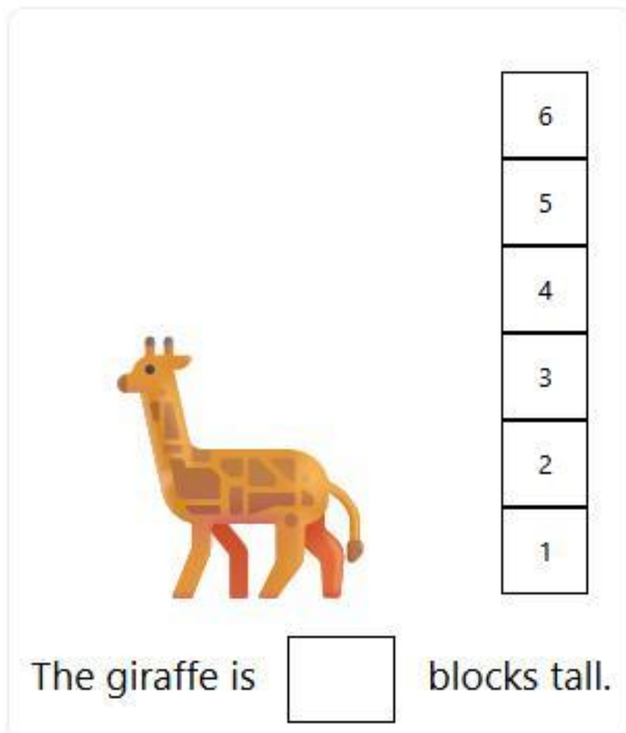

How many blocks tall is the object?

4.

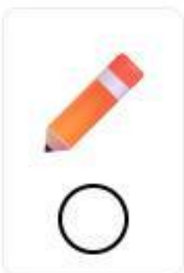

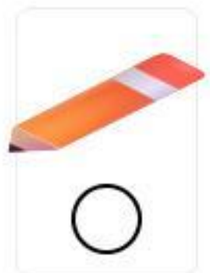

Tick the LONGER object.