Name: _____ Date: _____

Kindergarten Math: Counting & Comparing

1.

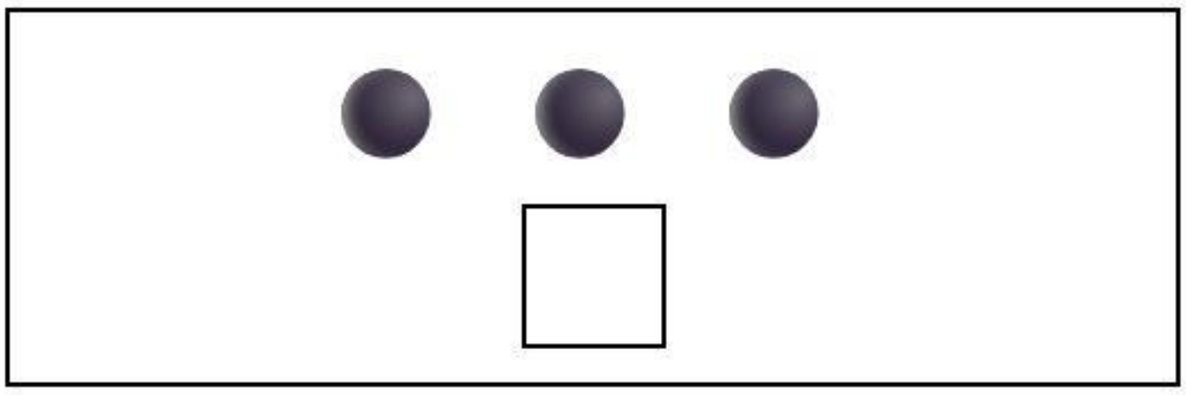

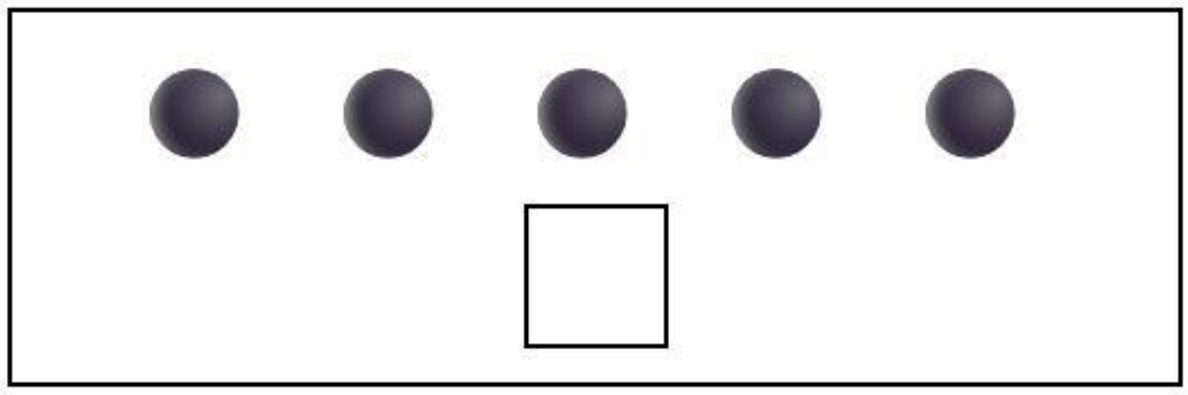

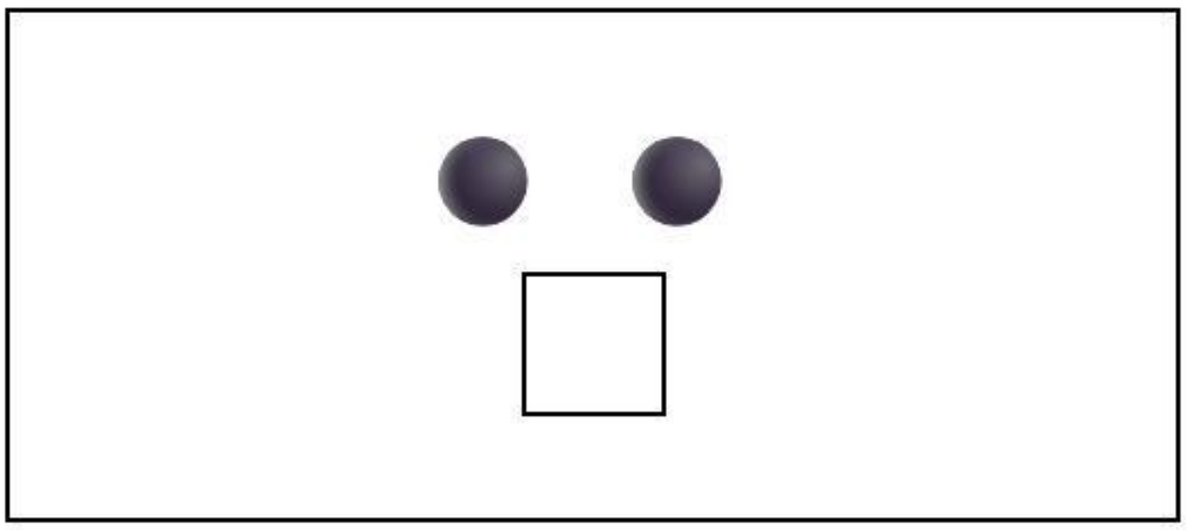

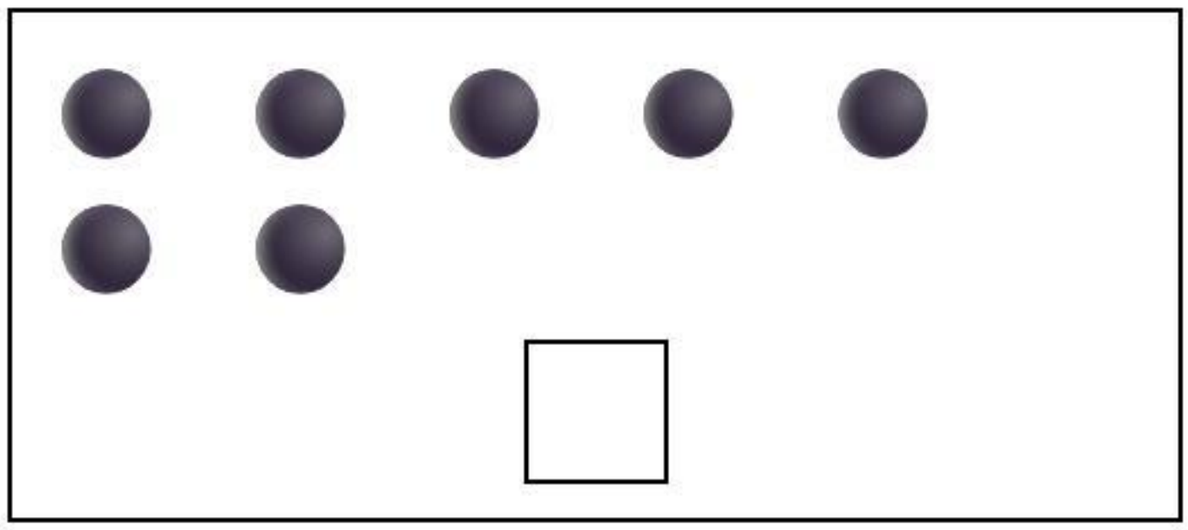

COUNT THE DOTS

Count the dots and write the number in the box.

2.

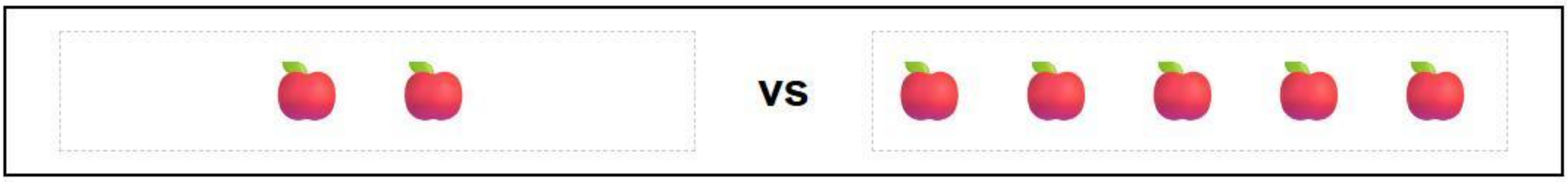

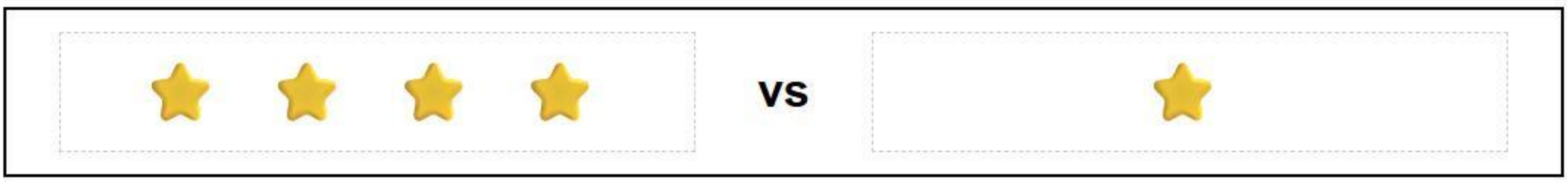

WHICH HAS MORE?

*Look at both groups. Circle the group that has **MORE** items.*

3.

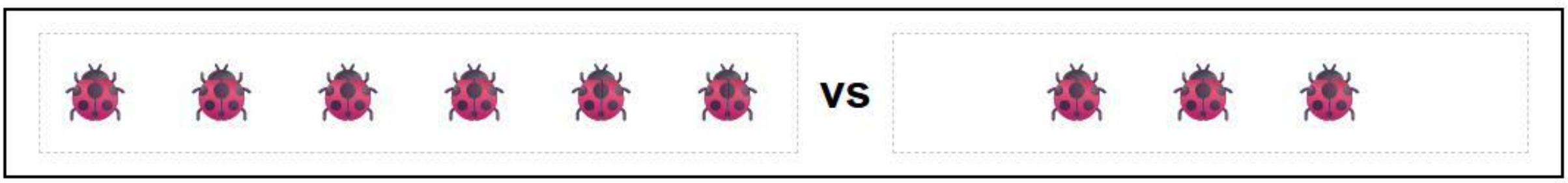

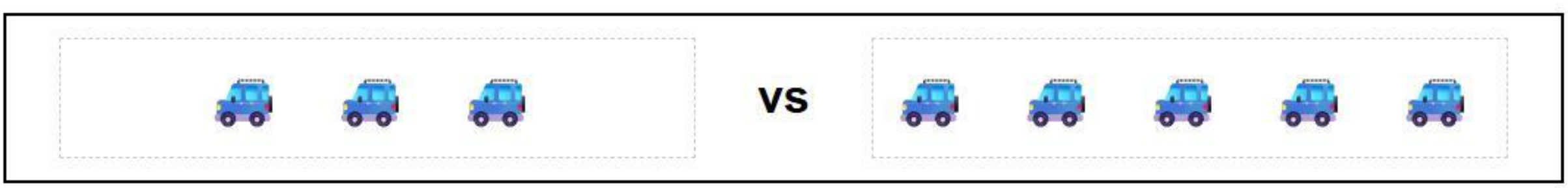

WHICH HAS LESS?

*Look at both groups. Circle the group that has **LESS** items.*