Name: _____ Date: _____

Number Line & Comparison Worksheet

1.

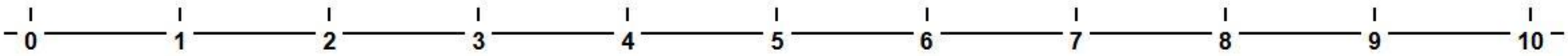

Use the number line to help you count.

2.

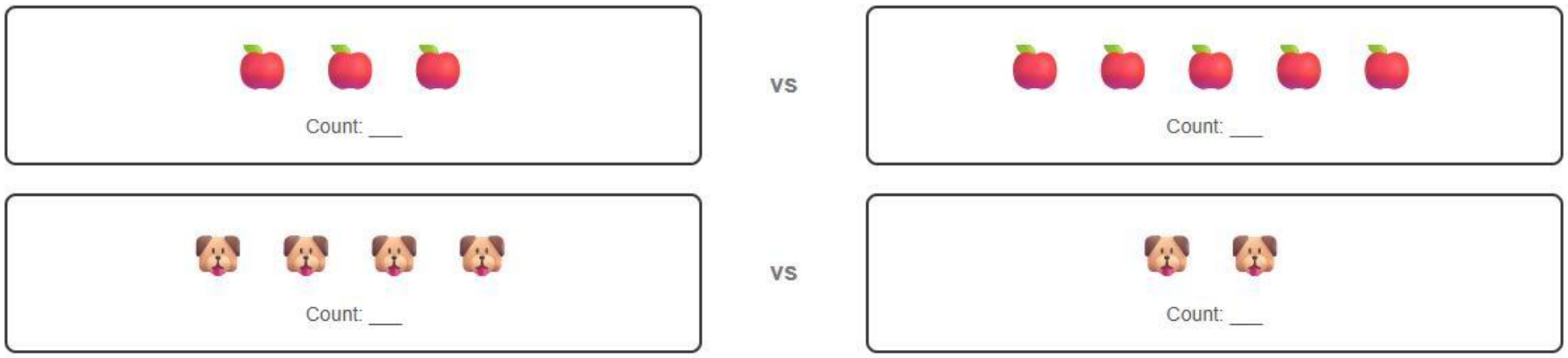

Count the items. Circle the box that has **MORE**.

3.

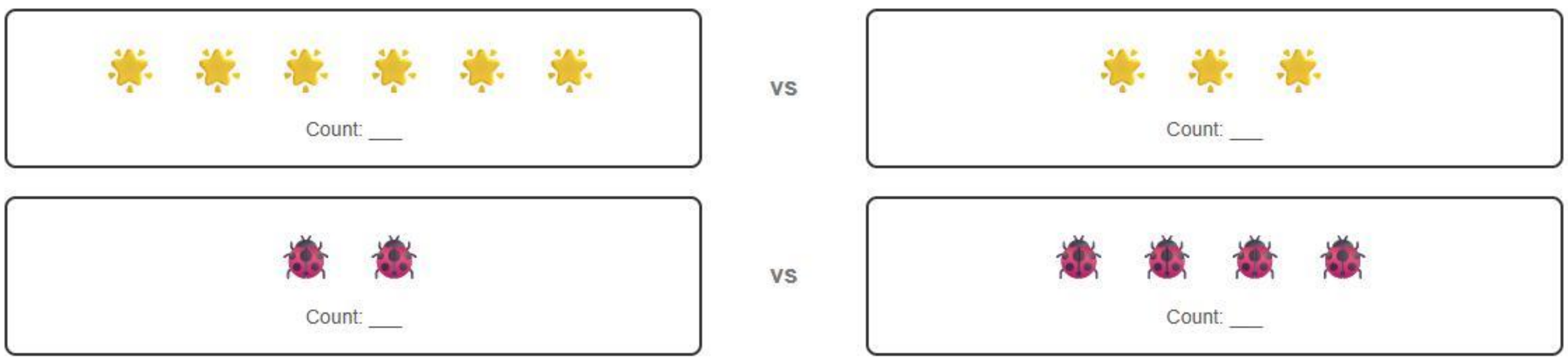

Count the items. Circle the box that has **LESS**.

4. Look at the numbers. Circle the **BIGGER** number.

3	or	**8**
9	or	**4**