Name: _____ Date: _____

FAVORITE FRUIT PICTOGRAPH

Look at the fruit chart below. Answer the counting questions and circle the correct answers for comparisons.

Apples	
Bananas	
Cherries	
Grapes	

Part 1: Count and Write

1. How many ? ☐
2. How many ? ☐
3. How many ? ☐
4. How many ? ☐

Part 2: Compare (Circle One)

5. Which has **MORE**? ( ) or ( )
6. Which has **LESS**? ( ) or ( )
7. Which has the **MOST**? ( ) ( ) ( )
8. Which has the **LEAST**? ( ) ( ) ( )