Name: _____ Date: _____

Tally Marks & Comparison

PART 1: COUNT AND TALLY

Count the items. Write the number and draw the tally marks.

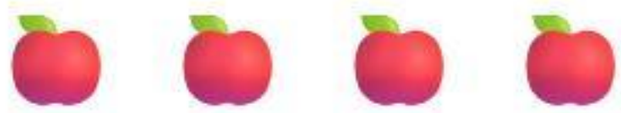	NUMBER	TALLY MARKS
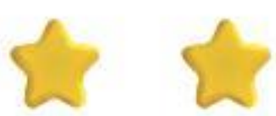	NUMBER	TALLY MARKS
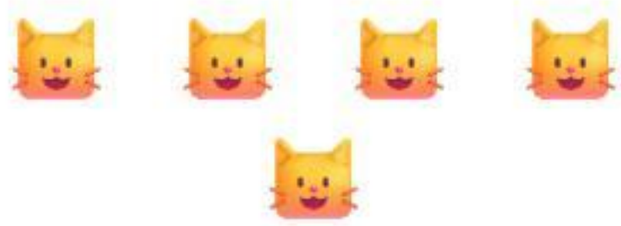	NUMBER	TALLY MARKS

PART 2: MORE OR LESS?

1.

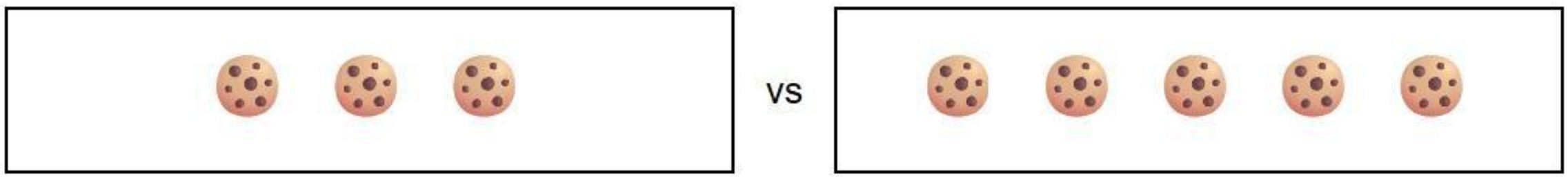

Circle the box that has MORE items.

2.

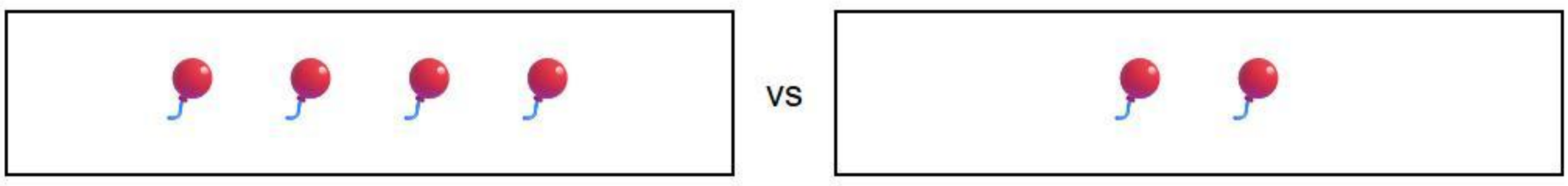

Circle the box that has LESS items.

3. Draw tally marks to show which is MORE.

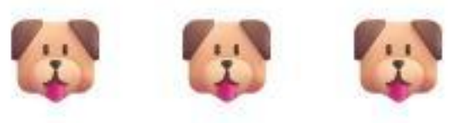 _____	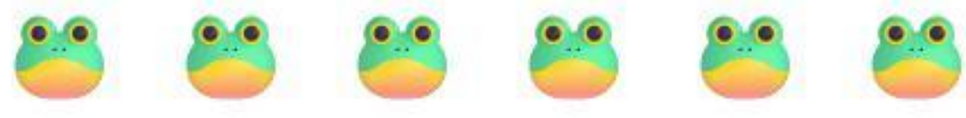 _____