Name: _____ Date: _____

TEN FRAME COUNTING: MORE VS LESS

PART 1:

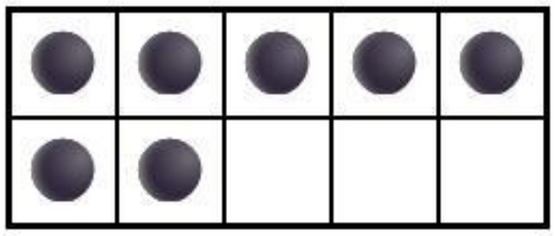

COUNT THE DOTS. CIRCLE THE FRAME THAT HAS MORE.

Count: _____

VS

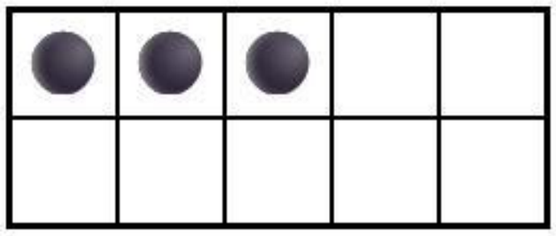

Count: _____

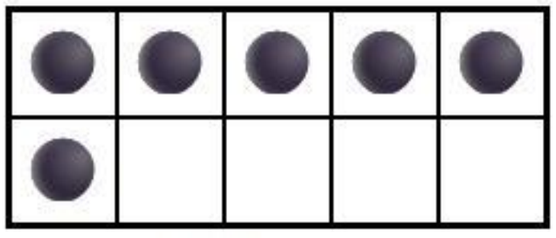

Count: _____

VS

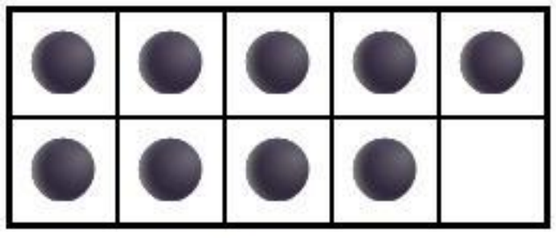

Count: _____

PART 2:

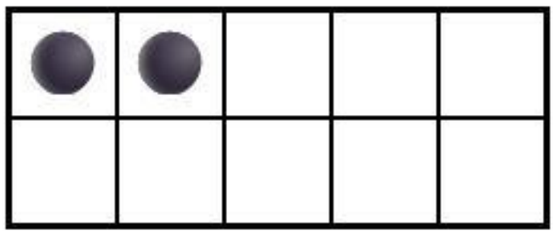

COUNT THE DOTS. CIRCLE THE FRAME THAT HAS LESS.

Count: _____

VS

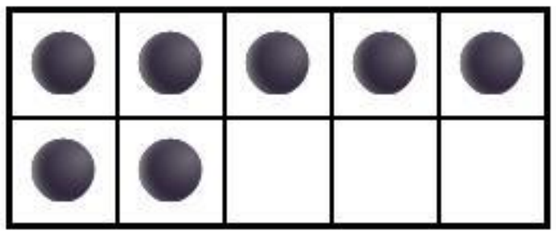

Count: _____

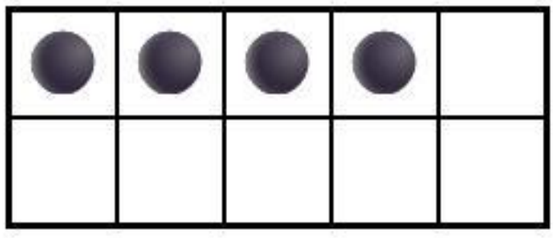

Count: _____

VS

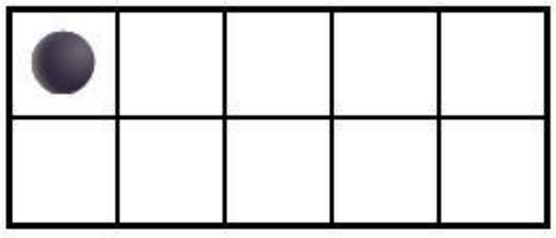

Count: _____