MONEY COMPARISON

Name: _____ Date: _____

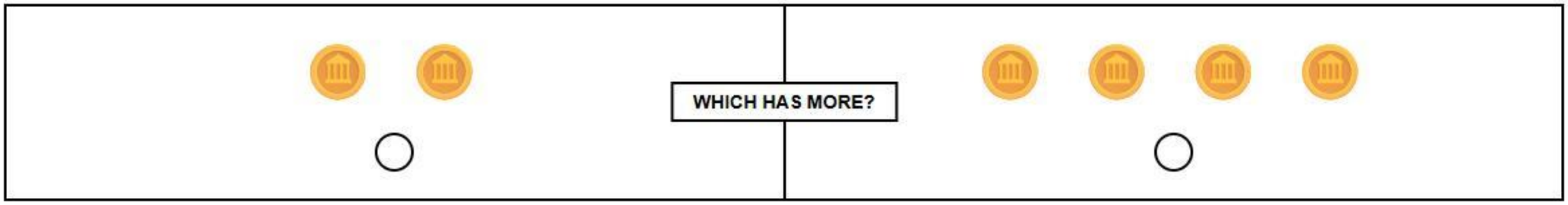

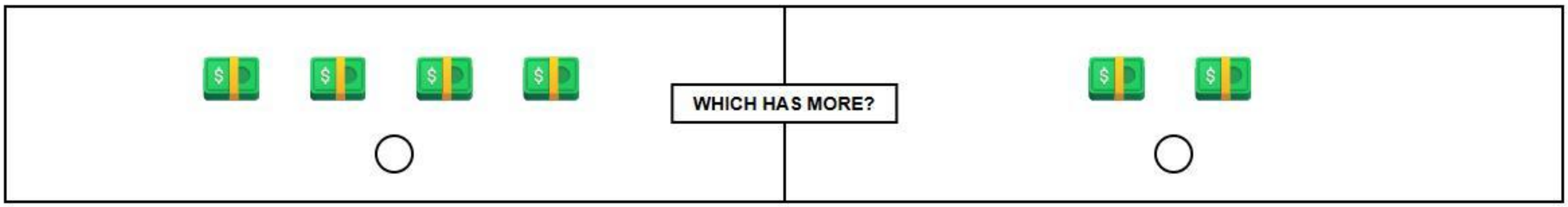

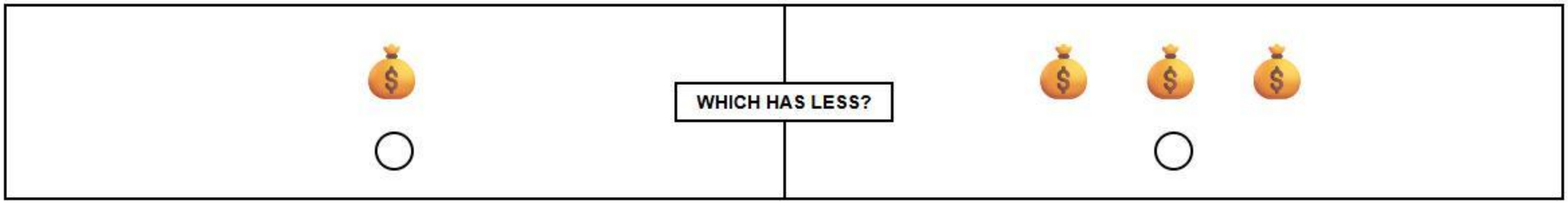

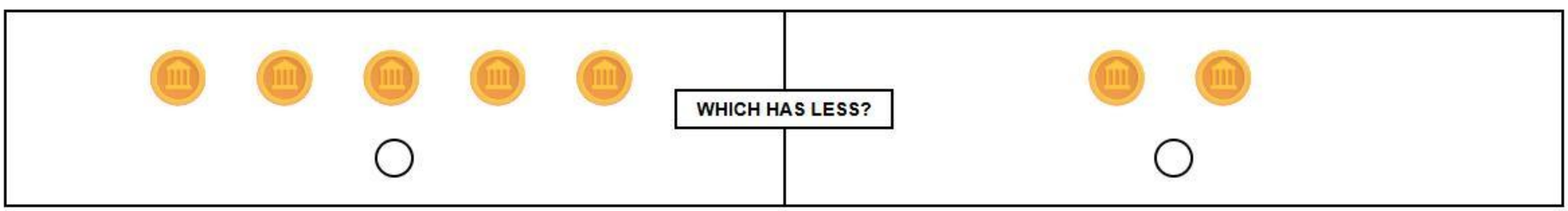

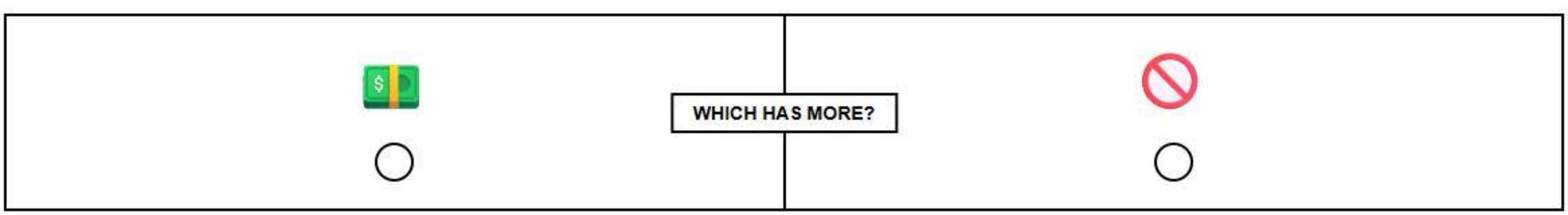

Instructions: Look at the money in each box. Circle the box that matches the question in the middle.