Name: _____ Date: _____

COIN VALUE MATCHING

Draw a line to match the coin to its value.

Penny 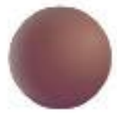	● ●	**5¢**
Nickel 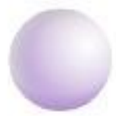	● ●	**25¢**
Dime 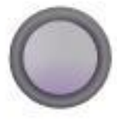	● ●	**1¢**
Quarter 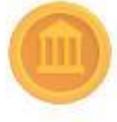	● ●	**10¢**