Name: _____ Date: _____

COIN EQUIVALENCY CHART

Study the chart below. See how many pennies equal each coin.

COIN NAME	PICTURE	VALUE	EQUAL TO PENNIES (🪙)
Penny	1¢	1 Cent	🪙
Nickel	5¢	5 Cents	🪙🪙🪙🪙🪙
Dime	10¢	10 Cents	🪙🪙🪙🪙🪙 🪙🪙🪙🪙🪙
Quarter	25¢	25 Cents	🪙🪙🪙🪙🪙 🪙🪙🪙🪙🪙 🪙🪙🪙🪙🪙

PRACTICE: COUNT AND MATCH

Write the value of the coins shown.

1. 5¢ = ☐ Pennies 🪙
2. 10¢ = ☐ Pennies 🪙
3. 🪙🪙🪙🪙🪙 = ☐ Cents
4. 1¢ + 1¢ = ☐ Cents