Name: _____ Date: _____

Math: Time Word Problems

Read the problem. Draw the hands on the clock face and write the digital time in the box.

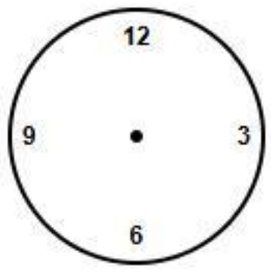

🚌 The school bus picks up Sam at **8:00**.
Show the time the bus arrives.

WRITE TIME

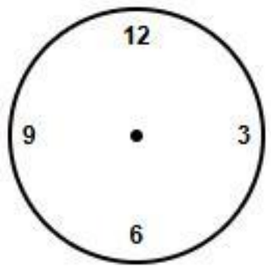

🎨 Art class starts at 10:00. It lasts for **half an hour**.
What time does art class end?

WRITE TIME

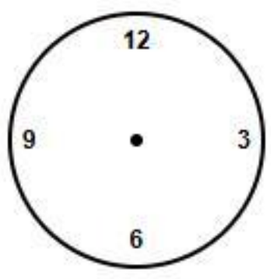

🥪 Mia eats lunch at **12:30**.
Show 12:30 on the clock.

WRITE TIME

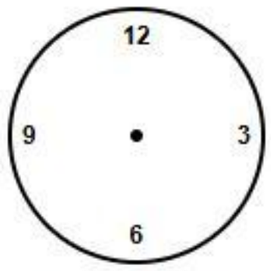

⚽ Soccer practice begins at 3:00. It lasts for **one hour**.
What time does practice finish?

WRITE TIME

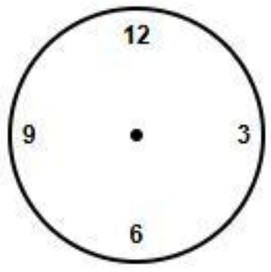

🛏️ It is 7:30. Bedtime is in **one hour**.
What time is bedtime?

WRITE TIME