Math Worksheet: Time

Name: _____ **Date:** _____

Look at the clocks below. Write the hour and minutes on the lines.

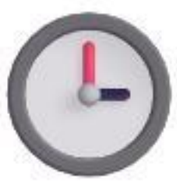

___ : ___

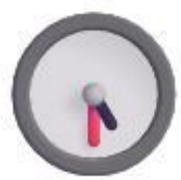

___ : ___

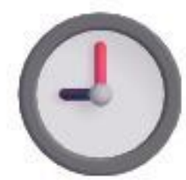

___ : ___

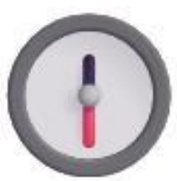

___ : ___

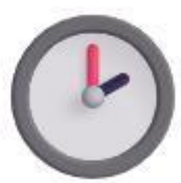

___ : ___

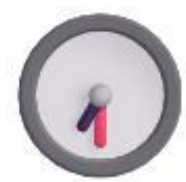

___ : ___

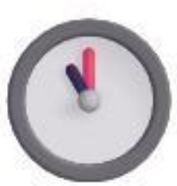

___ : ___

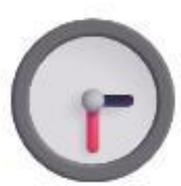

___ : ___

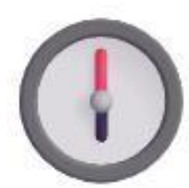

___ : ___