Name: _____ Date: _____

TIME PRACTICE ⏰

Draw the hour and minute hands on the clock face to match the time.

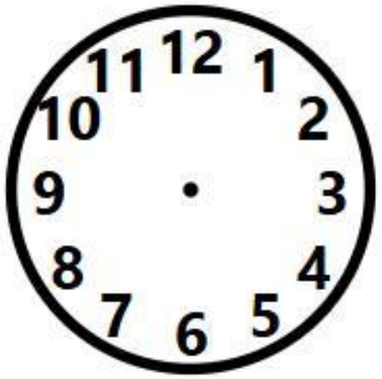

3:00

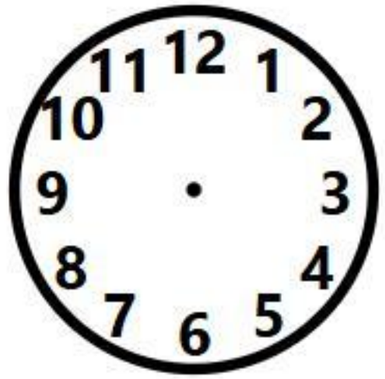

9:30

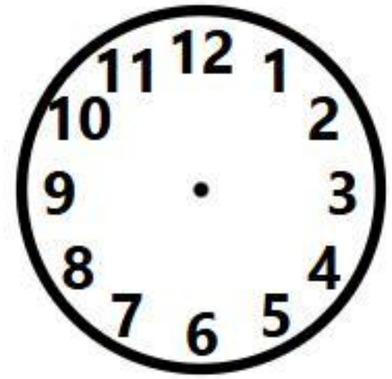

5:00

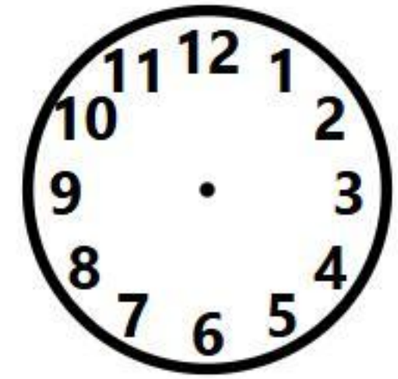

12:30

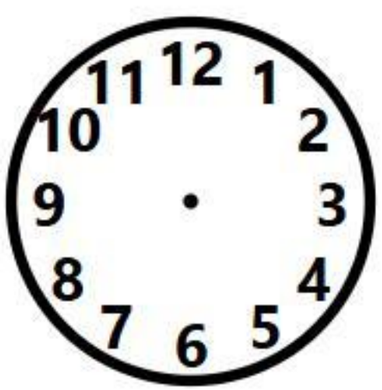

8:00

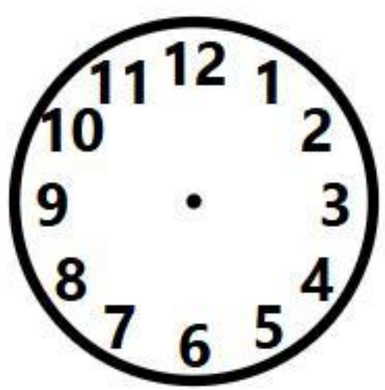

4:30