Name: _____ Date: _____

FRUIT LINE PLOT ACTIVITY

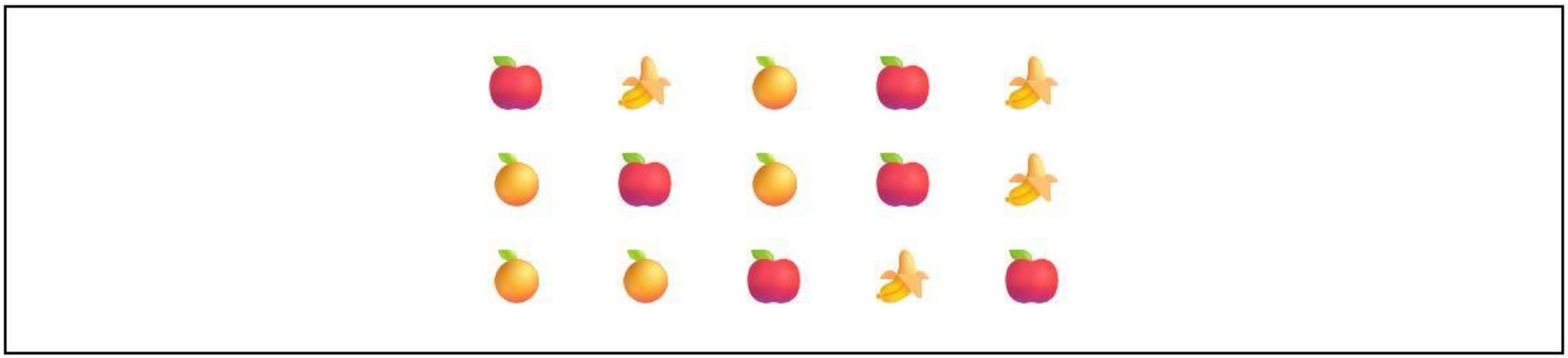

Step 1: *Count the fruits in the box below.*

Step 2: *Draw an **X** in the boxes above each fruit to show how many there are.*

🍎	🍌	🍊

Step 3: *Answer the questions.*

1. How many apples 🍎 are there? ☐

2. How many bananas 🍌 are there? ☐

3. Which fruit has the most? ☐