Weather Graphing Worksheet

Name: _____ Date: _____

1.

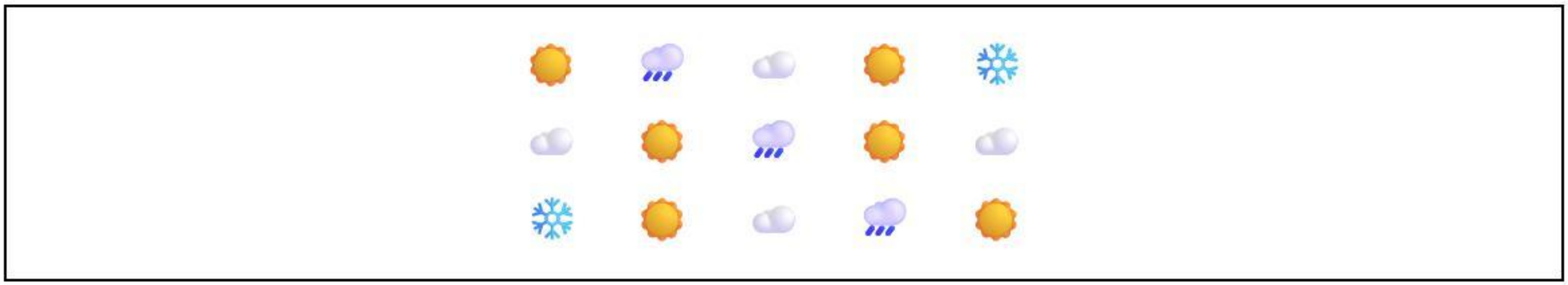

Count the weather items in the box:

_____ Count	_____ Count	_____ Count	_____ Count

2. Color the graph to match your count:

6				
5				
4				
3				
2				
1				
	Sunny	**Rainy**	**Cloudy**	**Snowy**

3. Answer the questions:

Which weather do you see the **most**? _____

Which weather do you see the **least**? _____

How many and are there in total? _____