Name: _____ Date: _____

Classroom Attendance

Look around the classroom. Draw a tally mark (|) for each student present.

CATEGORY	TALLY MARKS	COUNT
👦 **Boys**		
👧 **Girls**		
🎒 **Absent**		

DATA ANALYSIS

1. How many 👦 Boys? ☐

2. How many 👧 Girls? ☐

3. Circle the group that has **more**: 👦 or 👧

4. **Add** them together:

☐ (Boys) + ☐ (Girls) = ☐ (Total)