Name: _____ Date: _____

Tally Marks & Bar Graph

1.

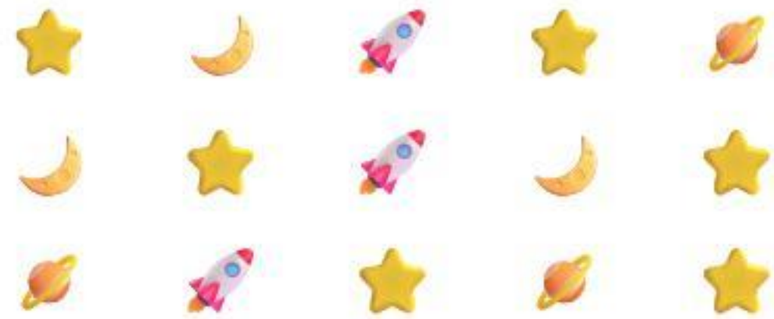

Count the space shapes below.

2. Tally Chart

Draw tally marks for each shape and write the total number.

SHAPE	TALLY MARKS	TOTAL
⭐		
🌙		
🚀		
🪐		

3.

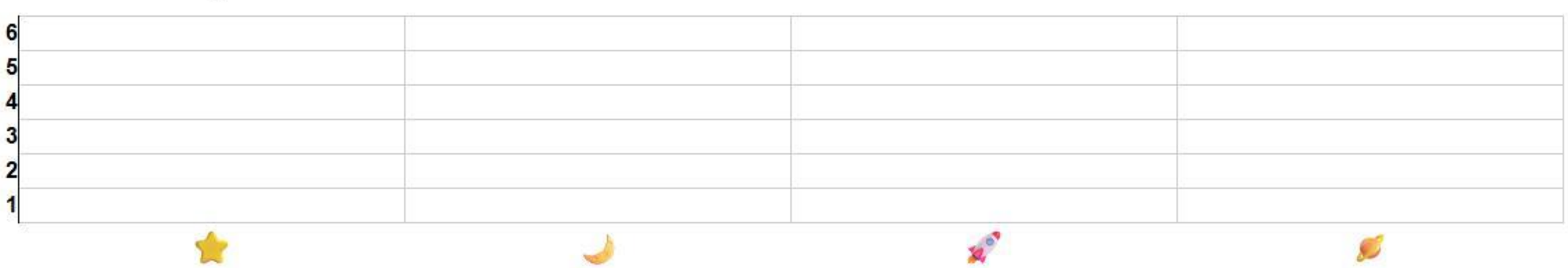

Bar Graph

Color the boxes to match your totals above.