Name: Date:

Shape Count & Graph

1.

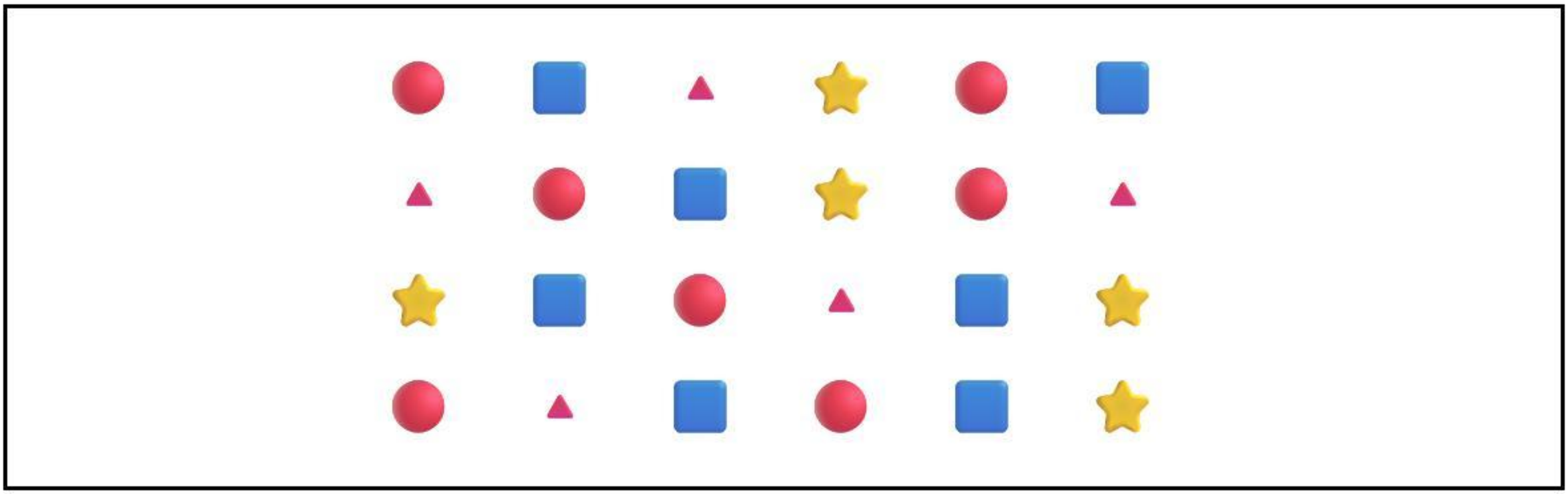

Count the shapes in the box below.
2.

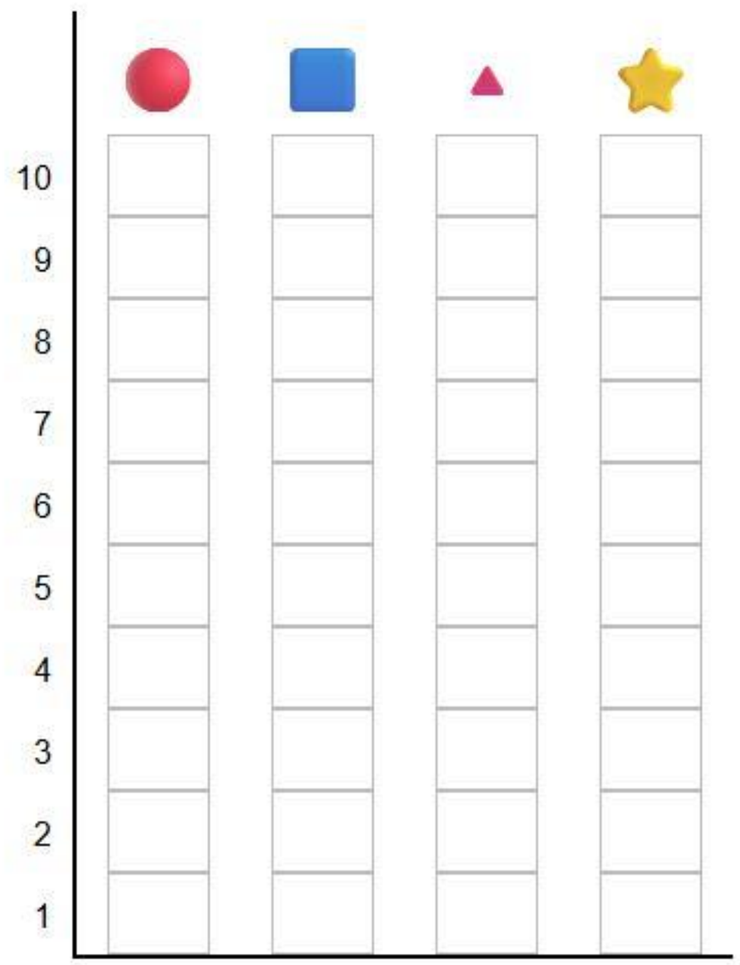

Color one box in the graph for each shape you find.

3. Write the total number for each shape.

= ☐ = ☐ = ☐ = ☐