Counting & Tally Marks

Name: _____ Date: _____

1.

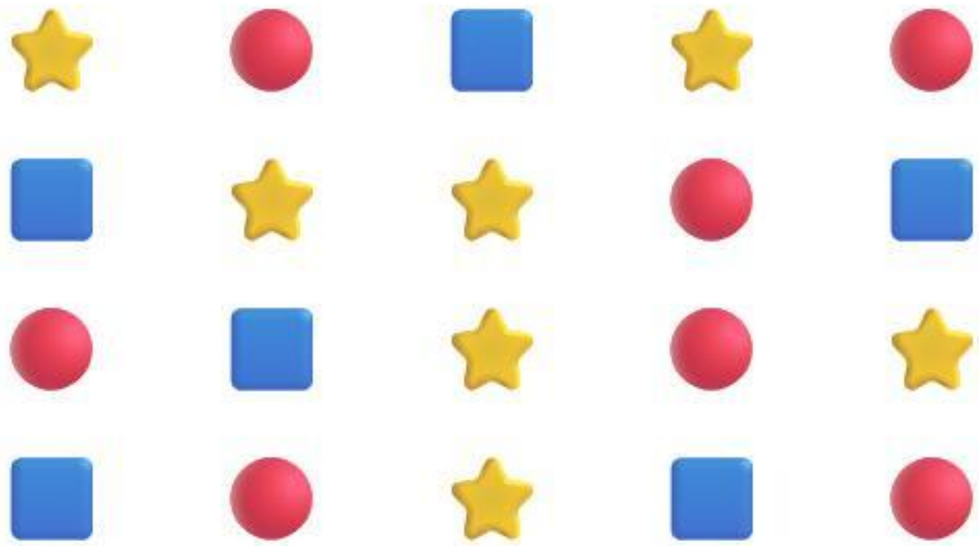

COUNT THE SHAPES

Look at the shapes in the box below. Count how many of each shape you can find.

2. MAKE A TALLY CHART

Draw tally marks (||||) for each shape and write the total number.

SHAPE	TALLY MARKS	TOTAL NUMBER
⭐		
🔴		
🟦		

3. ANSWER THE QUESTIONS

1. Which shape has the **most**? _____

2. Which shape has the **least**? _____

3. How many stars (⭐) and circles (🔴) are there altogether? _____