Name: _____ Date: _____

Count and Tally Worksheet

1.

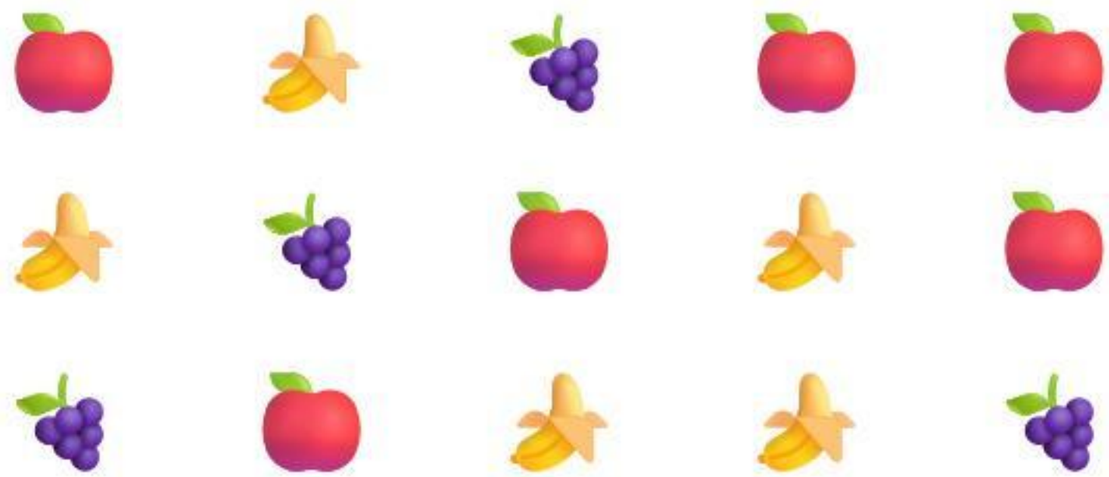

Look at the fruit survey data below.

2. Draw tally marks for each fruit and write the total number.

FRUIT	TALLY MARKS	TOTAL NUMBER
🍎		
🍌		
🍇		

3. Answer the questions.

Which fruit has the most? _____

Which fruit has the least? _____

How many fruits are there in total? _____