Name: _____ Date: _____

TALLY CHART WORKSHEET

1.

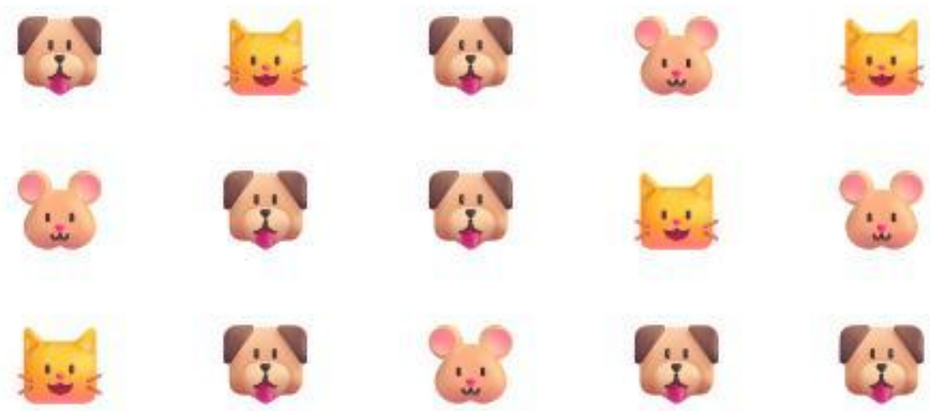

Count the animals:

2. Fill in the tally chart:

ANIMAL	TALLY MARKS	TOTAL NUMBER
🐶		
🐱		
🐹		

3. Answer the questions:

How many **dogs** 🐶 are there? _____

Which animal has the **most**? _____

How many animals are there **in total**? _____