Name: _____ Date: _____

# WEATHER GRAPHING

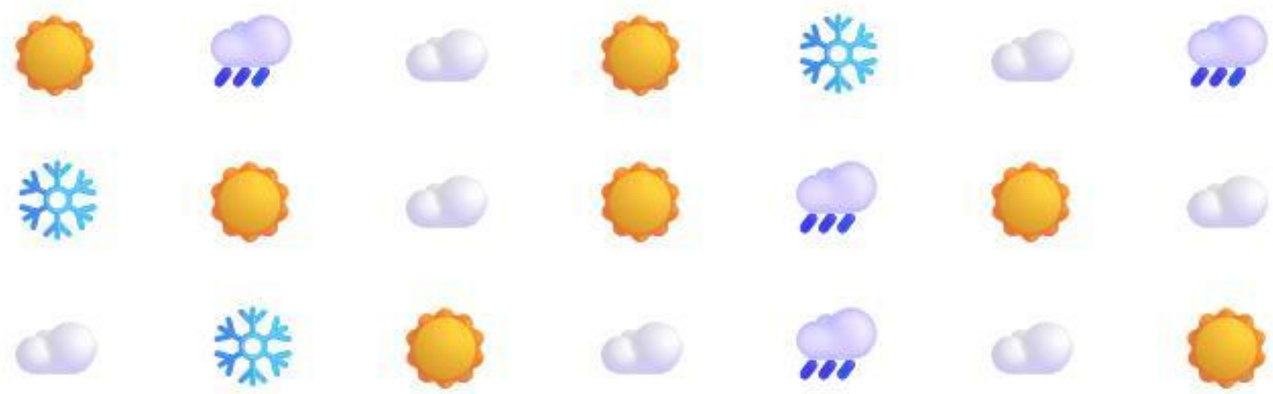

*Count the weather symbols in the box below. Color one square in the graph for each symbol you find.*

| | | | | |
|---|---|---|---|---|
| **7** | | | | |
| **6** | | | | |
| **5** | | | | |
| **4** | | | | |
| **3** | | | | |
| **2** | | | | |
| **1** | | | | |
| | 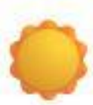 |  | 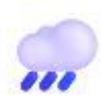 | 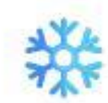 |
| | **Sun** | **Cloud** | **Rain** | **Snow** |

1. How many sunny days are there? ☐

2. Which weather do you see the most? (Draw it) ☐

3. How many rainy days are there? ☐