Name: _____ Date: _____

Tally the Shapes

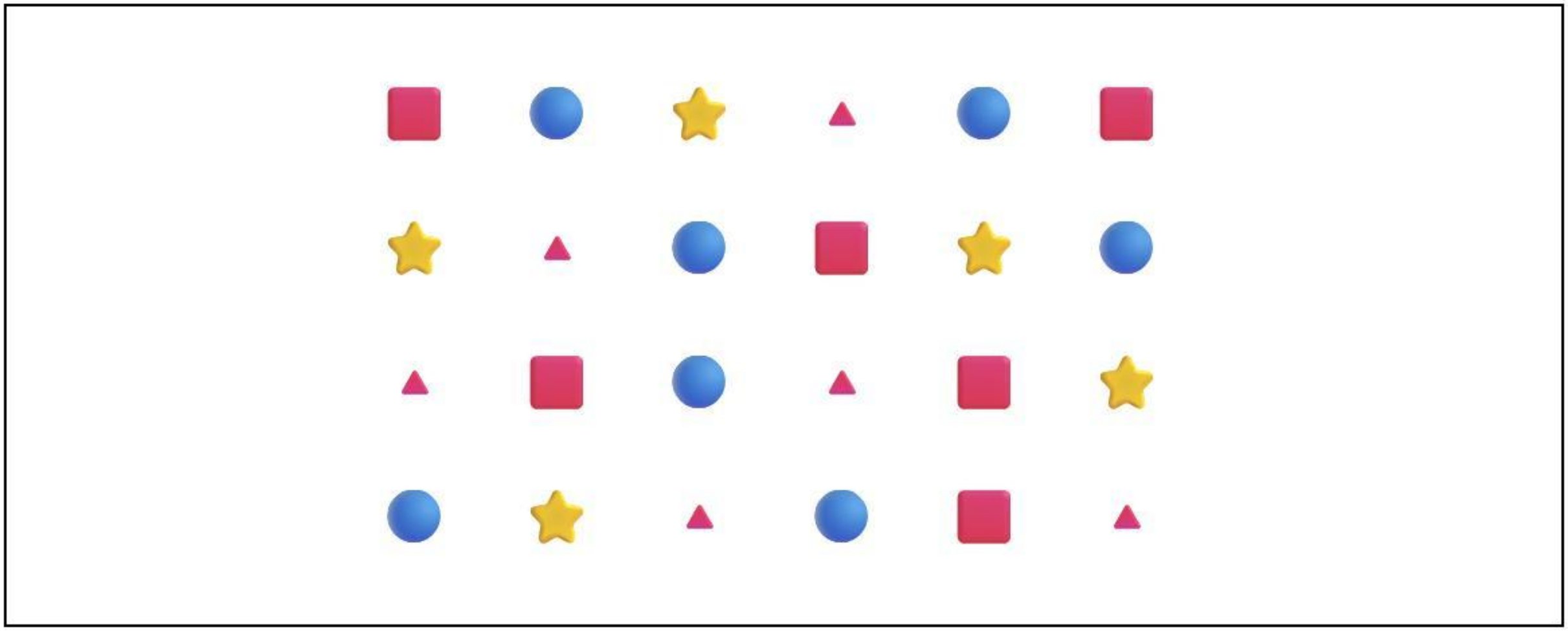

Directions: Count the shapes in the box. Draw tally marks in the chart and write the total number.

SHAPE	TALLY MARKS	TOTAL