Name: _____ Date: _____

Tally Marks & Bar Graphs

1. COUNT & WRITE

Look at the tally marks for each animal. Write the number in the box.

Animal	Tally Marks	Count
🐶 Dog	I I I I	
🐱 Cat	I I	
🐰 Rabbit	I I I I I	

2.

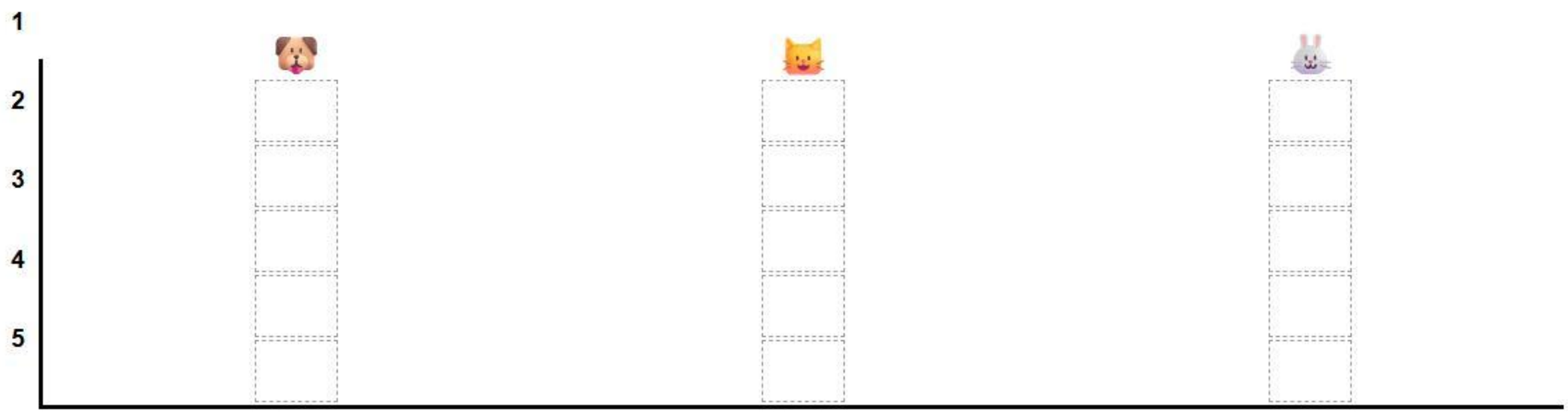

COLOR THE GRAPH

Color the boxes to match the number of animals above.

3. QUESTIONS

Which animal has the most? _____

How many cats are there? _____

How many animals in total? _____