Name: _____ Date: _____

Frequency Table: Count the Fruits

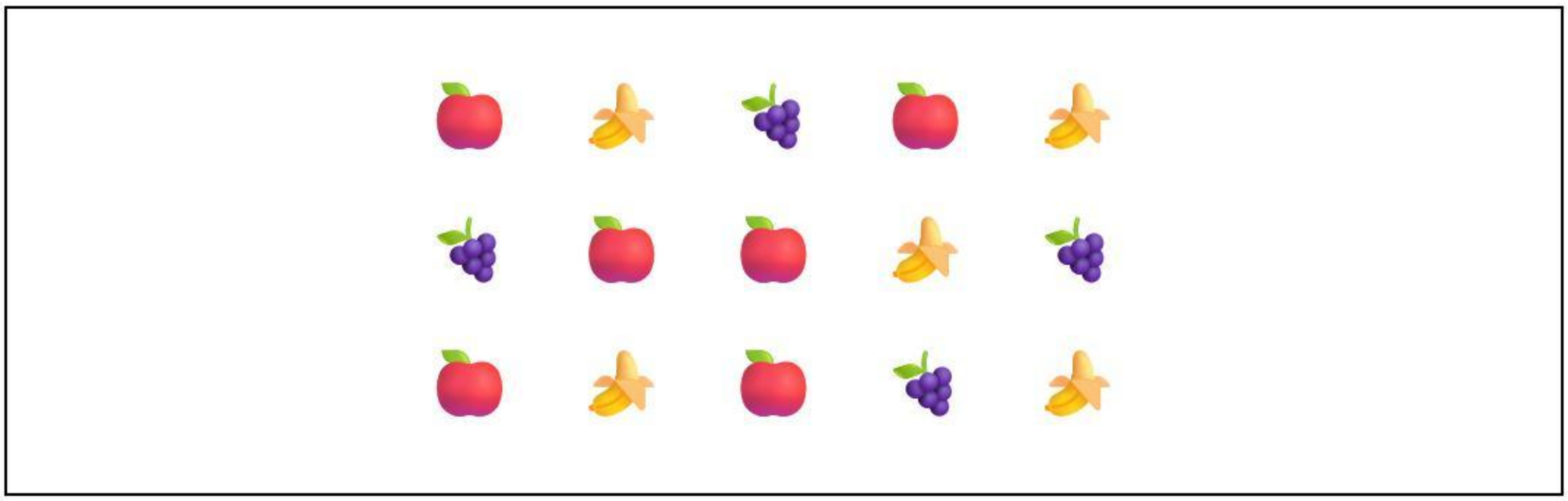

Look at the fruits in the box. Count how many there are of each kind and write the number in the table.

Fruit Item	Count (Write the number)
Apple	
Banana	
Grapes	

Bonus Activity: Count the Shapes

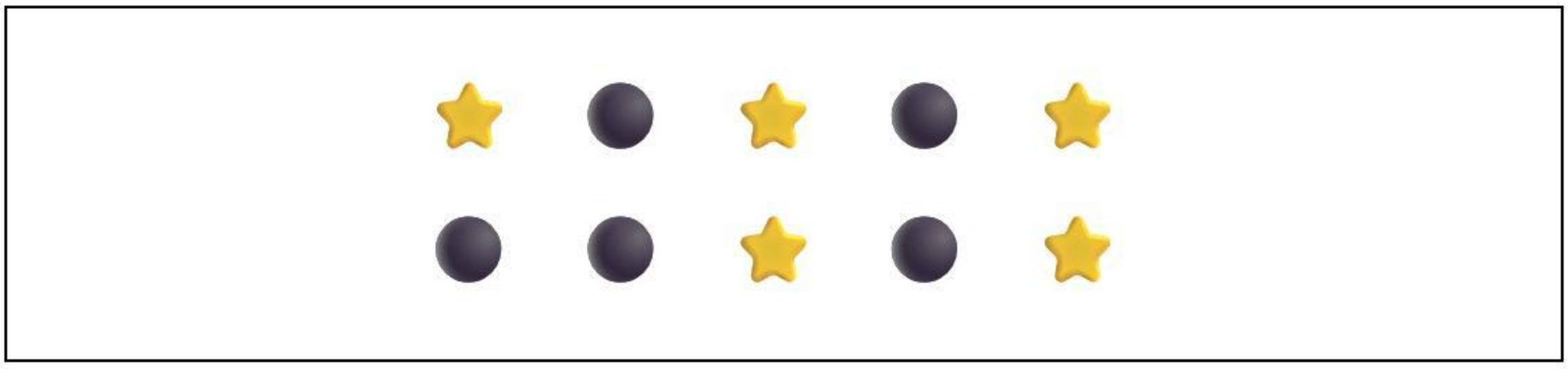

Count the stars and circles below.

Shape	Count
Star	
Circle	