Math Activity: Picture Graph Analysis

Name: _____ Date: _____

Look at the fruit graph below:

FRUIT NAME	COUNT THE PICTURES
Apples 🍎	🍎 🍎 🍎 🍎
Bananas 🍌	🍌 🍌
Oranges 🍊	🍊 🍊 🍊 🍊 🍊 🍊
Pears 🍐	🍐 🍐 🍐

1. Count and write the number for each fruit:

🍎 : ☐ 🍌 : ☐ 🍊 : ☐ 🍐 : ☐

2. Which fruit has the <u>MOST</u>? (Circle one)

🍎 🍌 🍊 🍐

3. Which fruit has the <u>LEAST</u>? (Circle one)

🍎 🍌 🍊 🍐

4. Draw a check mark (✓) next to the correct sentence:

☐ There are more 🍎 than 🍊.

☐ There are more 🍊 than 🍎.