Name: _____ Date: _____

TALLY CHART PRACTICE

Part 1: Count the tally marks and write the number in the box.

Item	Tally Marks	Total
Apple	| | | | | |	
Cat	| | | |	
Star	| | | | | | | |	
Pencil	| | |	

Part 2: Answer the questions using the chart above.

1. How many **Stars** are there? _____

2. Which item has the **most**? _____

3. Which item has the **least**? _____

4. How many **Cats** and **Pencils** together? _____