Science: Animal Groups

Name: _____ Date: _____

Instructions: *Look at the animal group on the left. Circle the animals that belong to that group.*

MAMMALS	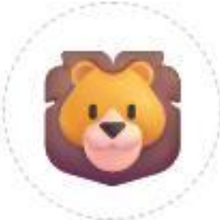	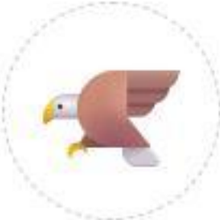	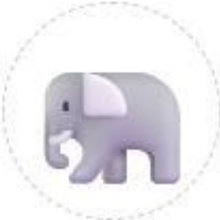	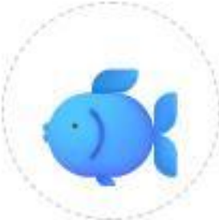
BIRDS	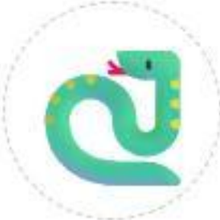	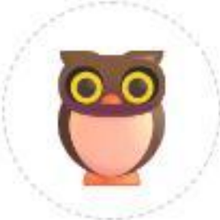	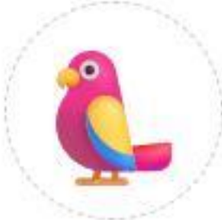	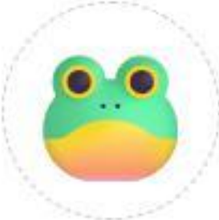
OCEAN ANIMALS	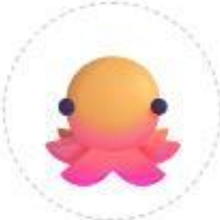	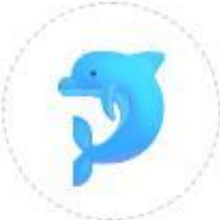	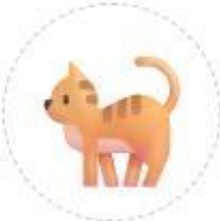	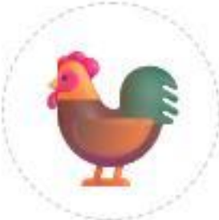
INSECTS	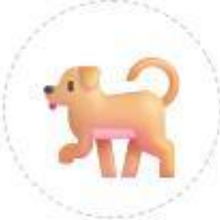	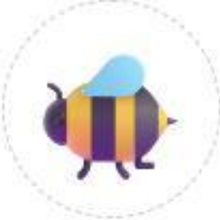	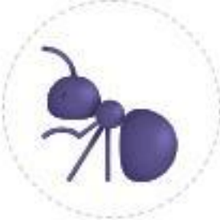	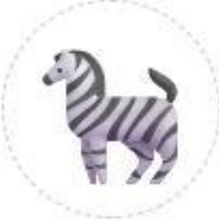
REPTILES	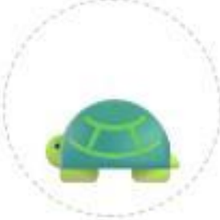	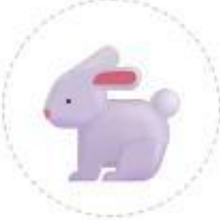	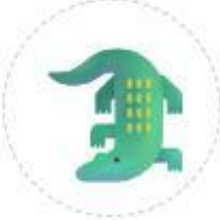	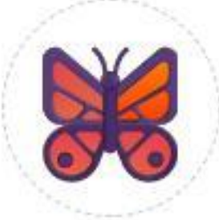

Score: _____ / 10