Weather Statistics

Name: _____ Date: _____

1.

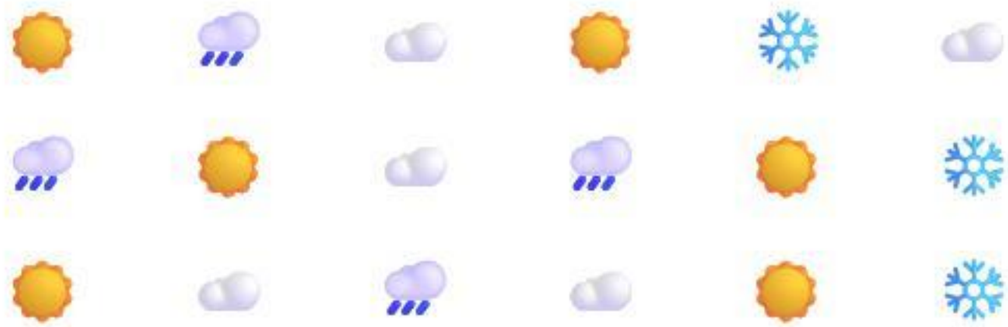

Count the weather items in the box:

2. Color the boxes to show how many of each:

6				
5				
4				
3				
2				
1				
	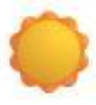		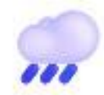	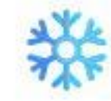

3. Write the totals:

Total 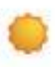 = _____ Total = _____ Total 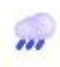 = _____ Total 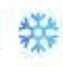 = _____