Name: _____ Date: _____

SINK OR FLOAT: DATA ANALYSIS

Object	Prediction	Sink ⬇️	Float ⬆️
Rock	?	◯	◯
Leaf	?	◯	◯
Key	?	◯	◯
Apple	?	◯	◯
Pencil	?	◯	◯
Coin	?	◯	◯

1. Make Tally Marks & Count

⬇️

SINK

(Draw Tally Marks Here)

Total:

⬆️

FLOAT

(Draw Tally Marks Here)

Total:

2. Circle the Answer

Which had more? ⬇️ Sink or ⬆️ Float

Did the 🍎 Sink or Float? ⬇️ Sink ⬆️ Float