MAGNET STRENGTH CHART

Name: _____ Date: _____

Guess how many paperclips each magnet can hold. Then test it!

MAGNET	MY PREDICTION (GUESS)	TEST RESULT (COUNT)
Horseshoe		
Bar Magnet		
Ring Magnet		
Wand Magnet		

Which magnet was the strongest?

(Circle One)