Science Worksheet

Topic: Forces & Machines

Name: _____

Date: _____

1.

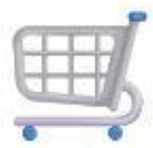

IS IT A PUSH OR A PULL?

*Look at the pictures. Circle the word **PUSH** or **PULL**.*

PUSH

PULL

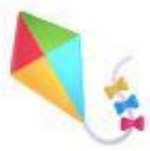

PUSH

PULL

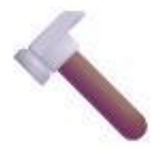

PUSH

PULL

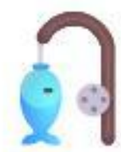

PUSH

PULL

2.

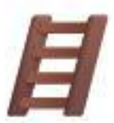

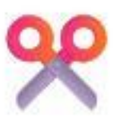

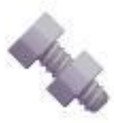

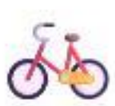

MATCH THE SIMPLE MACHINE

Draw a line to connect the picture to the correct name.

Wedge

Wheel

Inclined Plane

Screw

3. DRAW A FORCE

*Draw a picture of you **pushing** something heavy.*

Draw here