Magnet Sorting Worksheet

Name: _____ Date: _____

Directions: Look at the magnet pairs. Do the poles facing each other attract (pull) or repel (push)? Cut out the boxes at the bottom and glue them in the correct column.

Hint: Opposites attract (N + S). Same sides repel (N + N or S + S).

ATTRACT **(Pull Together)** 🤝 🧲	**REPEL** **(Push Apart)** ✋ 💥

✂ Cut out these magnet pairs ✂

N	S	N	S	N	S	S	N	S	N	S	N	S	N	S	N	S	N	N	S	N	S