Name: _____ Date: _____

Magnetic Strength Comparison

STEP 1: THE EXPERIMENT

Use your magnets to pick up paperclips 📎. Count how many paperclips each magnet can hold. Write the number in the box.

Magnet Type	Picture	How Many 📎 ?
Horseshoe		
Bar Magnet		
Ring Magnet		

STEP 2: PICTURE GRAPH

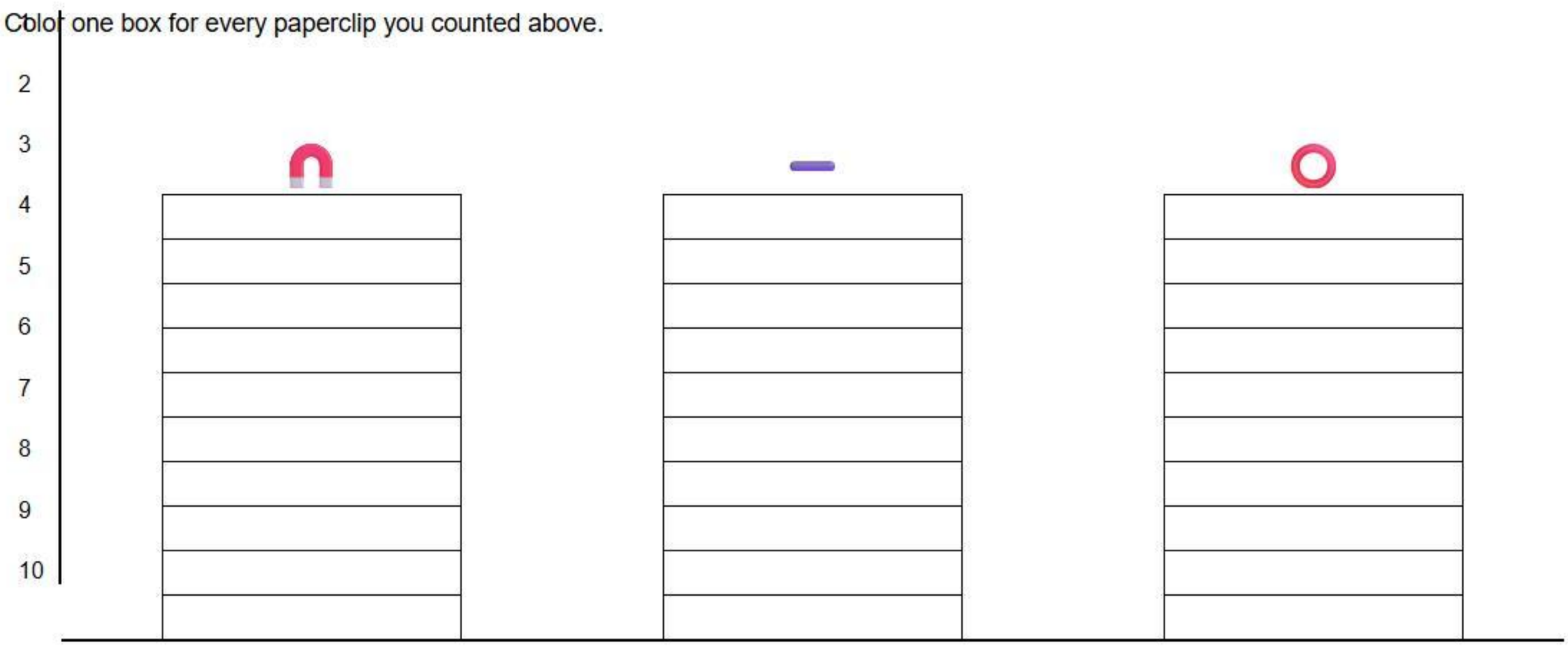

Color one box for every paperclip you counted above.

STEP 3: RESULTS

Circle the correct answer.

1.

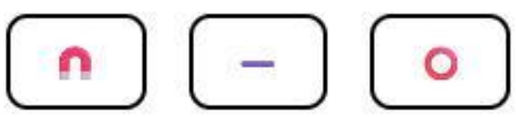

Which magnet was the STRONGEST? 💪

2.

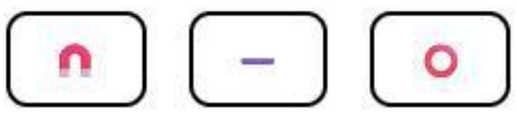

Which magnet was the WEAKEST? 📉