Name: _____ Date: _____

MY NEIGHBORHOOD MAP

Social Studies: Map Symbols & Keys

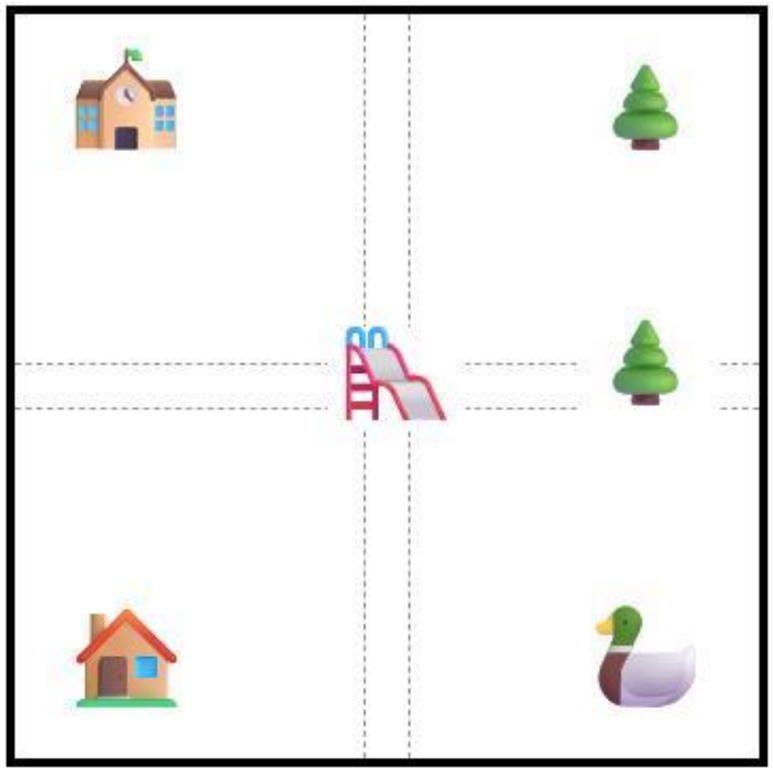

THE MAP

MAP KEY

= House

= School

= Forest

= Pond

= Park

---

1. Look at the Map Key. What does this symbol mean?

House | Pond | School

2. Count the trees on the map. Write the number: ____

3. Find the School on the map. Circle it with your pencil.

4. Is the Park in the middle of the map? YES | NO